HENRY PARK PRIMARY SCHOOL
MATHEMATICS
2015 PRIMARY 2
QUIZ 1

30

Name: _____ ( ) Parent's Signature:

Class: Primary 2 _____ _____

Date: _____ Duration : 45 minutes

Section A: Multiple Choice Questions (4 x 1 mark)

Choose the correct answer and write its number in the brackets provided.

1. In 169, the value of the digit '1' is _____.

   1) 1
   2) 10
   3) 100
   4) 1000 ( )

2. In 251, the digit '5' is in the _____ place.

   1) ones
   2) tens
   3) hundreds
   4) thousands ( )

3. 517 + 36 = _____

1) 543
2) 553
3) 643
4) 877 ( )

4. 635 - 219 = _____

1) 326
2) 416
3) 424
4) 426 ( )

Section B: Open - Ended Questions

Question 5 to 7 carry 1 mark each. Question 8 to 12 carry 2 marks each. Fill in your answers in the boxes provided.

5. Write the number in words.

537	

6. 672 = 600 + [ ] + 2

7. 200 less than 980 is [ ]

8.

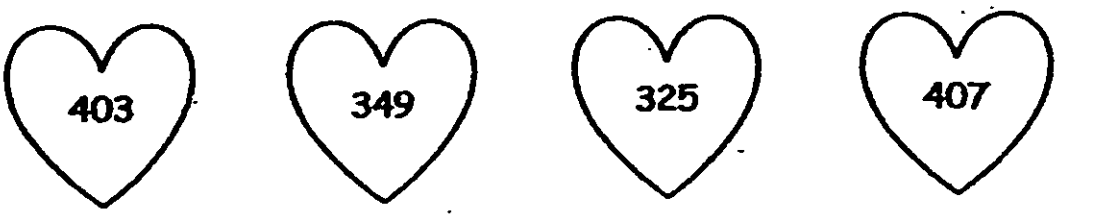

Arrange these numbers in order. Begin with the greatest number.

[ ] , [ ] , [ ] , [ ]

greatest

9. What number comes next? Fill in the missing numbers.

925 , 920 , 915, [ ] , 905 , 900 , [ ]

10. 801 - [ ] = 287

11. [ ] - 193 = 458

12. Look at the numbers below.

Use each digit <u>once</u> only.

3	0	7

Form the <u>smallest</u> 3-digit <u>even</u> number.

The answer is [ ]

Section C: Problem Sums

Question 13 to 15 carry 3 marks each. Question 16 carries 4 marks.
Read each question carefully. Show your **equations** and **workings** clearly in the spaces provided.

13. Mr Lim sold 257 bowls of noodles on Monday.
He sold 306 bowls of noodles on Tuesday.
How many bowls of noodles did he sell on both days?

Working

He sold _____ bowls of noodles on both days.

14. Meiling baked 423 cookies.
She baked 214 more cookies than Susan.
How many cookies did Susan bake?

Working

Susan baked _____ cookies.

15. There are 500 balloons at a fun fair.
347 balloons are blue and the rest are yellow.
How many yellow balloons are there?

Working

There are _____ yellow balloons.

16. Ali had 365 marbles.
Bala had 425 marbles.

(a) How many more marbles did Bala have than Ali?

Working

Bala had _____ more marbles than Ali.

(b) How many marbles did they have altogether?

They had _____ marbles altogether.

-END OF PAPER-

Primary School Test Paper Singapore
Save Your Money, Save Your Time, No More Worries
Powered by www.testpaper.biz

EXAM PAPER 2015
LEVEL : PRIMARY 2
SCHOOL : HENRY PARK PRIMARY SCHOOL
SUBJECT : MATHEMATICS
TERM : QUIZ 1

Q1	Q2	Q3	Q4
3	2	2	2

Q5. Five hundred and thirty seven

Q6. 70 Q7. 780 Q8. 407 (greatest) , 403, 349, 325

Q9. 910 Q10. 514 Q11. 651 Q12. 370

Q13. 563
M: 257 T: 306 → 257+306=563

Q14. 209 cookies → M:423, S:423-214=209

Q15. 153 yellow balloons →500-347=153

Q16a. Bala had 60 more marbles than Ali→-365=60

Q16b. 790 marbles →425+365=790

Get PSJ Private Tutor to Guide you through Exams Now!
Contact www.privatetutor.com.sg