Red Swastika School
Primary 2
Revision Paper 1
Mathematics

/ 40

Name: _____ ( ) **Date:**

Class: P2 / _____ **Duration: 40minutes**

Parent's signature: _____

Section A: 14 marks (2 marks each)
Choose the correct answer and write its number in the brackets provided.

1 9 x 5 = _____

(1) 14
(2) 40
(3) 45
(4) 95 ( )

2 4 groups of 7 is the same as _____.

(1) 4 + 4 + 4 + 4
(2) 7 + 7 + 7 + 7
(3) 7 x 7 x 7 x 7
(4) 4 x 4 x 4 x 4 x 4 x 4 x 4 ( )

/ 4

3 8 threes = _____ x 4

(1) 24
(2) 12
(3) 3
(4) 6 ( )

4 Mrs Tan wants to give 40 sweets equally to 10 children.
How many sweets does each child get?

(1) 30
(2) 10
(3) 3
(4) 4 ( )

5 What is the missing number in the blank?

_____ x 2 = 6 + 2 + 2

(1) 10
(2) 6
(3) 5
(4) 4 ( )

6 2 x 5 = _____ ÷ 4

(1) 10
(2) 20
(3) 30
(4) 40 ( )

8

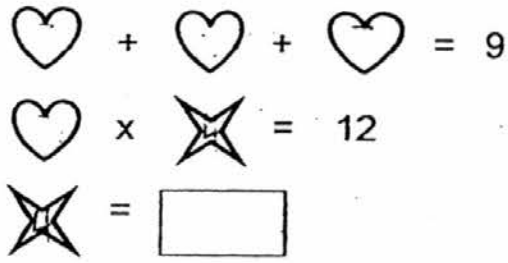

7 What is the missing number in the box?

(1) 6
(2) 8
(3) 3
(4) 4 ( )

Section B: 14 marks (2 marks each)
Work out the following sums and write the answers in the spaces provided.

8 What is the missing number in the pattern below?

12, 16, _____ , 24, 28, 32

Ans: _____

4

9

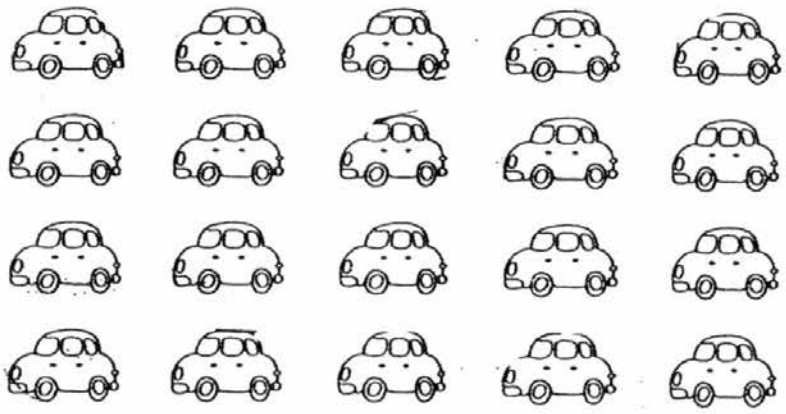

Circle the toy cars to show groups of 5. Write a multiplication equation to show the total number of toy cars below.

_____ x _____ = _____

10 When I multiply a number by 3, I get 27. What is the number?

Ans: _____

11 30 ÷ 5 = 2 x ☐

Ans: _____

6

12 Sam gave some stickers to 8 friends.
Each friend got 4 stickers.
How many stickers did Sam give altogether?

Ans: _____

---

13 How many tens are there in 5 x 4?

Ans: _____

---

14 I am thinking of a 2-digit number.
When I divide the number by 2, I get 9.
What number do I get if I divide this 2-digit number by 3?

Ans: _____

6

Section C: 12 marks (4 marks each)
Do the following sums. Show your workings and number equations clearly.

15 Mrs Goh bought 9 packets of cookies. There were 3 cookies in each packet.

(a) How many cookies did Mrs Goh buy altogether?

Mrs Goh bought _____ cookies altogether.

(b) Her son ate 15 of the cookies she bought. How many cookies did Mrs Goh have left?

Mrs Goh had _____ cookies left.

4

16 Jim went to the bookshop 3 times in February. He bought 2 pencils and 4 books every time he was there.

(a) How many pencils and books did Jim buy altogether each time he went to the bookshop?

Jim bought _____ pencils and books each time he went to the bookshop.

(b) How many pencils and books did Jim buy in February?

Jim bought _____ pencils and books in February.

4

17 Winnie baked 40 cakes. She put all the cakes equally into boxes of 5.

(a) How many boxes did Winnie use?

Winnie used _____ boxes.

(b) Winnie sold 7 boxes of the cakes she baked.
How many cakes did she sell altogether?

Winnie sold _____ cakes altogether.

END OF PAPER

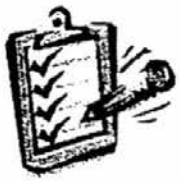

Please check your work carefully.

4