SINGAPORE CHINESE GIRLS' SCHOOL (PRIMARY)
PRIMARY 2 MATHEMATICS
TOPICAL TEST 4
UNIT (5 & 6) : LENGTH AND MASS

Name: _____

Class: Primary 2

Marks: /20

Date: _____ Parent's Signature: _____

Section A (2 x 1marks)

For each question, 4 options are given. One of these is the correct answer. Make your choice (1, 2, 3 or 4) and write it in the bracket provided.

1.

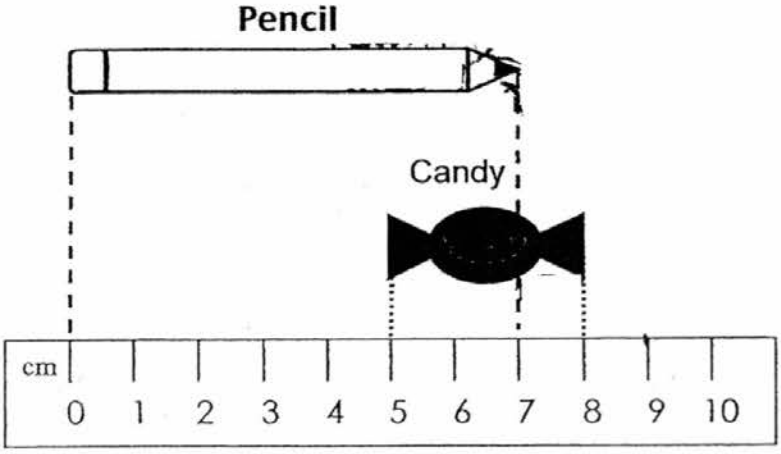

Study the picture.

The total length of the Pencil and Candy is _____ cm.

(1) 2 (2) 6

(3) 8 (4) 10 ( )

2. Fiona is 55kg. Fiona's sister is 18kg lighter than her. How heavy is her sister?

(1) 37kg (2) 43 kg

(3) 63kg (4) 73kg ( )

Section B (4 x 2 marks)

For each question, write your answer in the space provided.

3. The total length of 2 ropes A and B is 200cm.
   Rope A is 79cm.
   What is the length of Rope B?

   The length of rope B is _____ cm.

4. The chart below shows the height of 4 pupils.

Name	Height
Amy	129 cm
Belle	137 cm
Carol	155 cm
Diane	120 cm

   Carol is taller than the shortest pupil by _____ cm.

5.

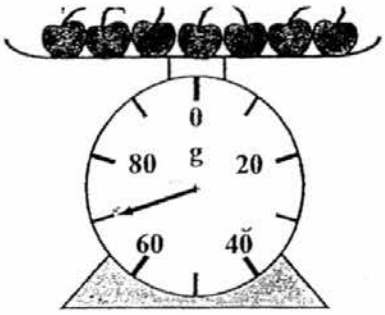

The mass of each 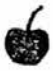 is _____ g.

6.

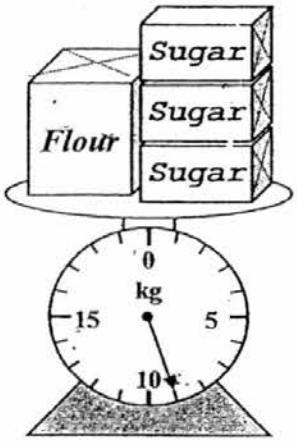

Study the diagram below.

Given that the mass of the box of flour is 3 kg, the mass of one packet of sugar is _____ kg.

Section C
Questions 7 and 8 (2 x 3 marks)
Questions 9 (1 x 4 marks)

For each question, show your workings clearly.

7. Mandy used 118 cm of ribbon and had 54 cm of ribbon left. What was the length of the ribbon she had at first?

She had _____ cm of ribbon at first.

---

8. A mango weighs 300g.
It is 95g heavier than an apple.
What is the mass of the apple?

The apple is _____ g.

---

9. Sara is 157cm tall.
Rachel is 32cm shorter than her.

a) What is Rachel's height?

Rachel's height is _____ cm.

b) What is the total height of Sara and Rachel?

Their total height is _____ cm.

@@@@@ End of Test @@@@@@