Red Swastika School
Primary 1
Review Test 1
Mathematics

50

Name: _____ ( ) **Date:** 3rd Oct 2012

Class: Pr.1/_____ **Duration:** 1 hour

Parent's Sign.: _____

Section A: 10 marks (2 marks each)
Choose the correct answer and write its number in the brackets provided.

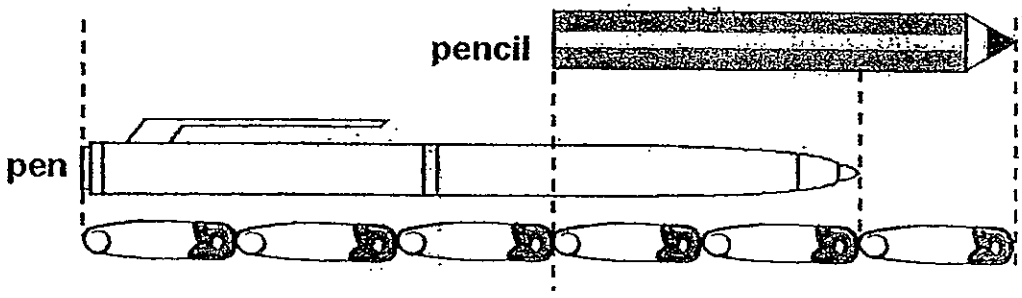

Study the picture below and answer Question 1

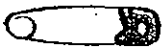 stands for 1 unit.

1) The total length of the pen and the pencil is _____ units.

1) 5
2) 2
3) 3
4) 8

( )

2

33

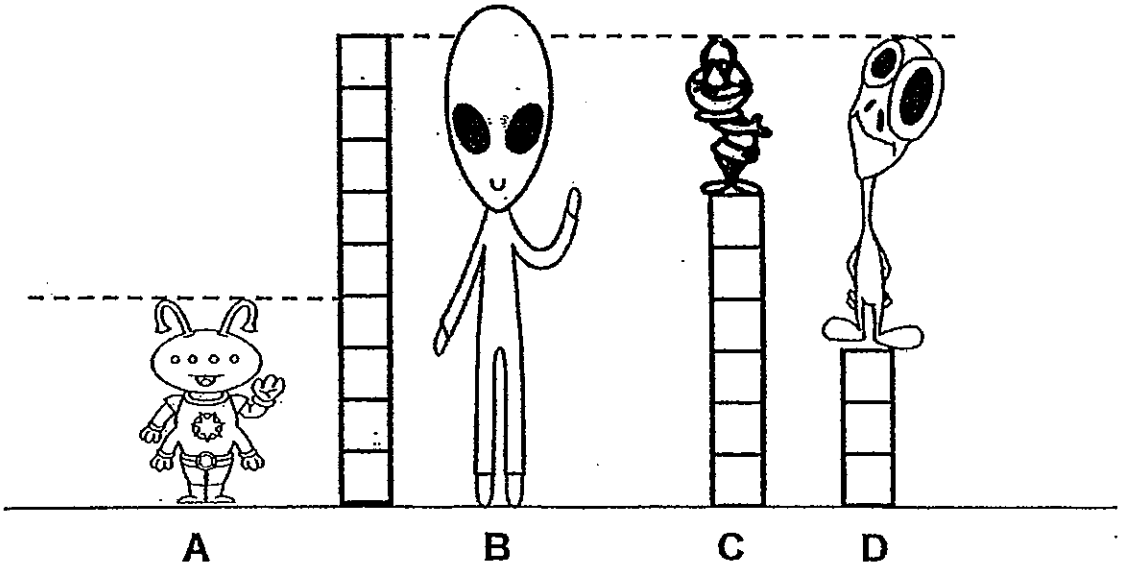

2) Which alien is the shortest?

1) A
2) B
3) C
4) D ( )

3) Which one of the clocks below shows half past six?

1) 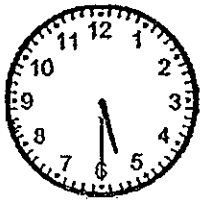

2) 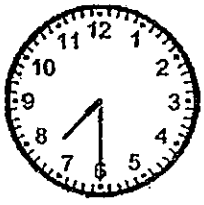

3) 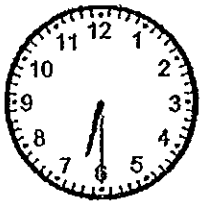

4) 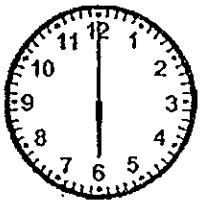

( )

4

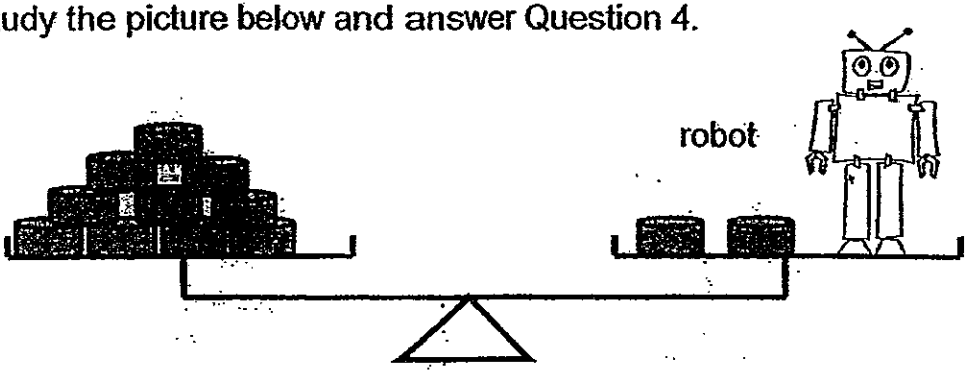

Study the picture below and answer Question 4.

stands for 1 unit.

4) What is the mass of the robot?

1) 10
2) 9
3) 8
4) 7 ( )

5)

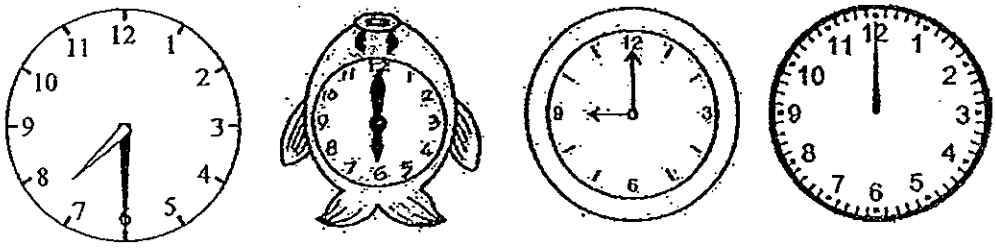

Which clock shows the correct time?

Clock A	Clock B	Clock C	Clock D
half past 8	5 o'clock	half past 9	12 o'clock

1) Clock A
2) Clock B
3) Clock C
4) Clock D ( )

4

35

Section B: 24 marks (2 marks each)
Work out the following sums. Show all your workings and write the answers in the spaces provided.

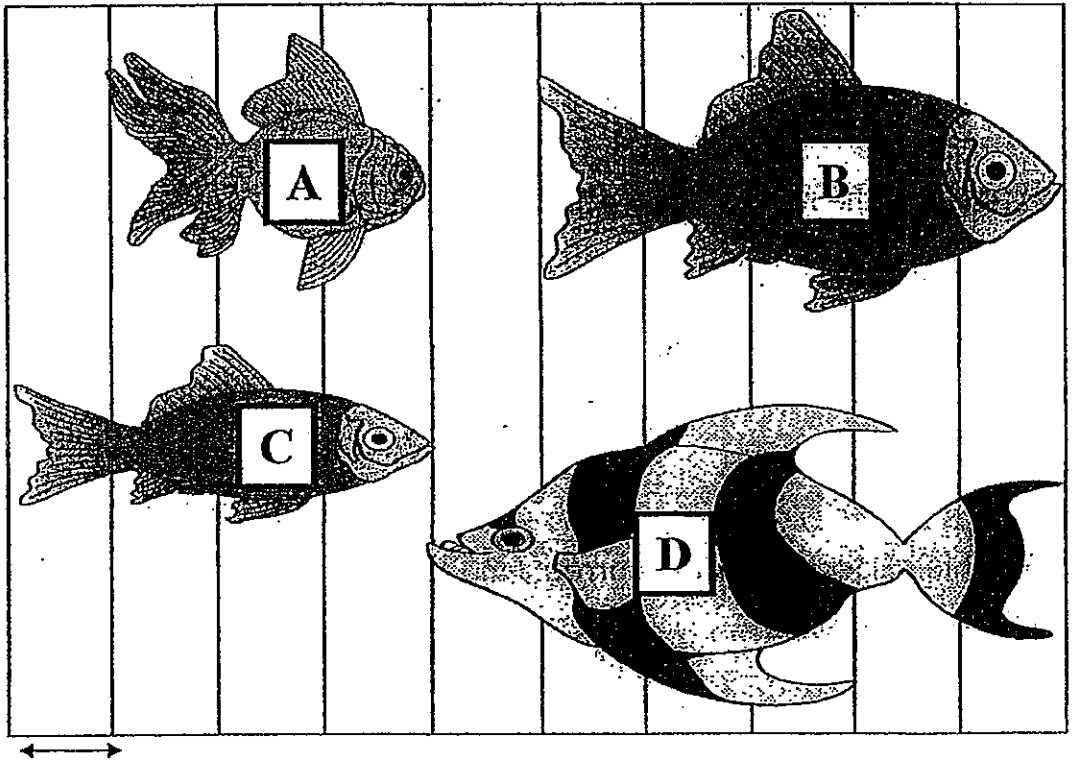

Look at the diagram below and answer Questions 6 and 7.

6) Fish D is about _____ units long.

7) The total length of Fishes A, B and C is about

_____ units long.

4

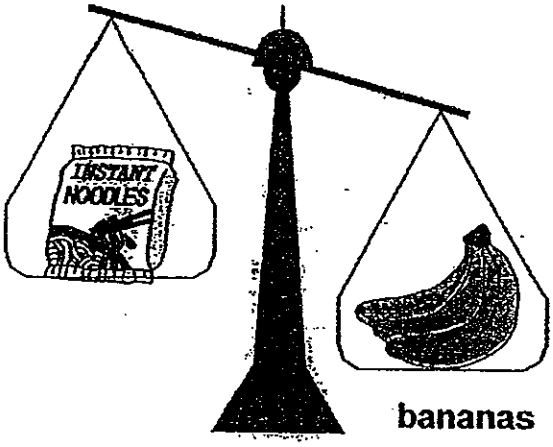

Look at the diagram below and answer Question 8.

Fill in the blank with **heavier than, lighter than** or **as heavy as**

8) The packet of instant noodles is _____ the bunch of bananas.

---

9)

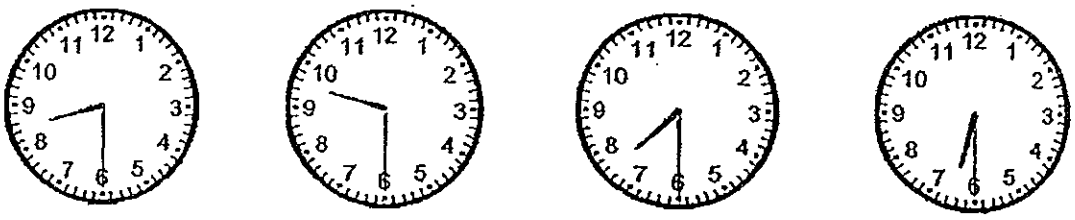

Sitinah is going to the market. She leaves her house at **half past 7**. She takes **1 hour** to reach the market.

<u>Circle</u> the clock which shows the time Sitinah reaches the market.

4

37

The table below shows the animal feeding times at a zoo.
Use it to answer Questions 10 and 11.

Afternoon feeding times Feeding sessions are held daily)	Animal Exhibits
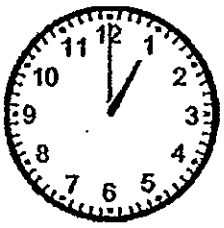	Giraffes 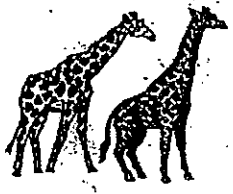
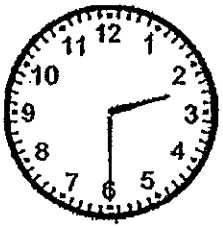	White Tigers 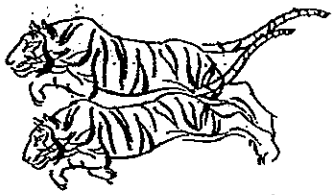
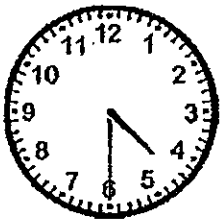	Polar Bears 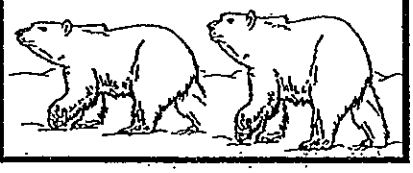

Mrs Lim and her son, Tom, reached the zoo at **12 o'clock.**
Tom wanted to watch the zookeepers feed the animals.

10) Tom watched the feeding of _____ at **1 o'clock.**

11) Tom and his mother left the zoo at **4 o'clock.**
Which animal feeding would they miss?

Ans: _____

/ 4

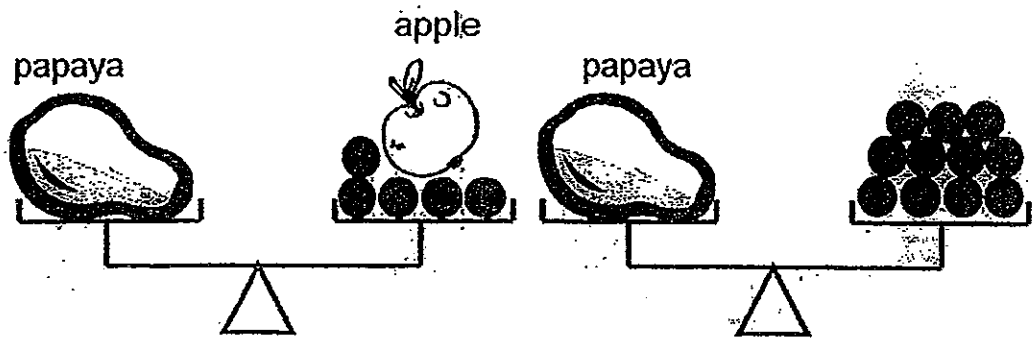

Study the pictures below and answer Questions 12 and 13.

Each ● stands for 1 unit.

12) What is the mass of the apple?

Ans: _____units

13) What is the total mass of the apple and papaya?

Ans: _____units

4

39

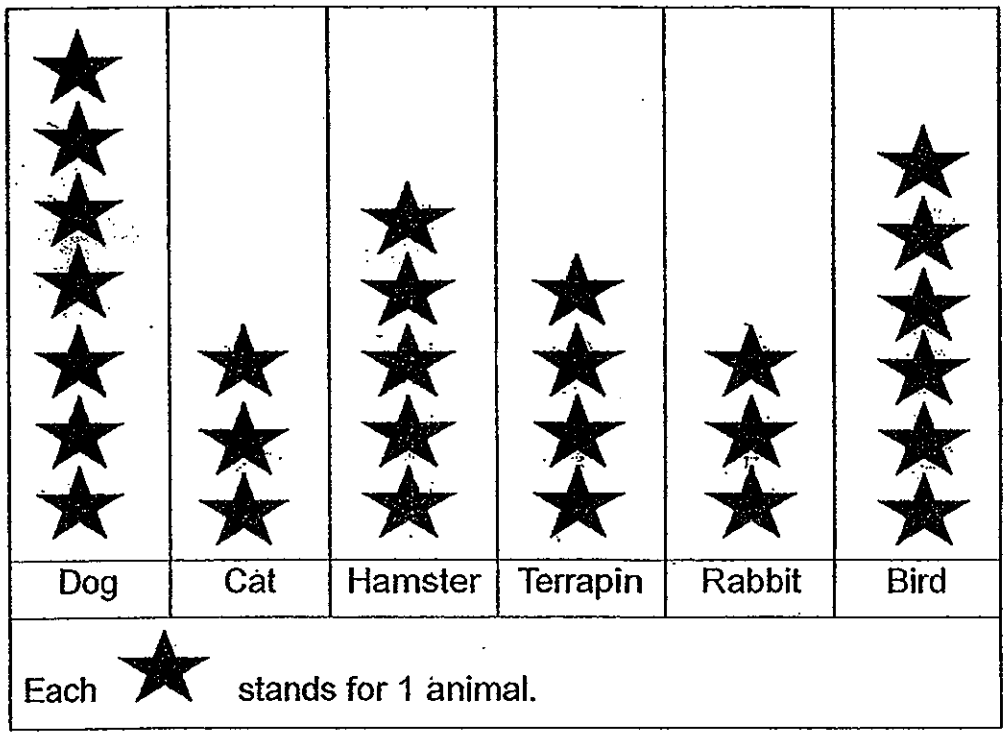

The graph below shows the number of animals in a pet shop.
Study it carefully and answer Questions 14 to 17.

14) There is an equal number of _____ and

_____

15) There are _____ more dogs than rabbits.

16) There are _____ animals in the pet shop altogether.

17) If all the hamsters are sold, there will be _____ animals left.

/ 8

Section C : 16 marks (4 marks each)
Do the following sums. Show your workings and statements clearly.

18)

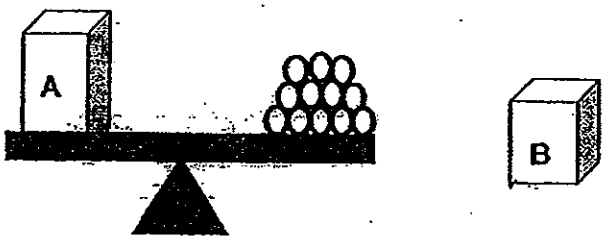

Each O stands for 1 unit.

Box A has a mass of 12 units.
Box B is 2 units lighter than Box A.

(a) What is the mass of Box B?

The mass of Box B is _____ units.

(b) What is the total mass of Box A and Box B?

The total mass of Box A and Box B is _____ units.

4

4

19)

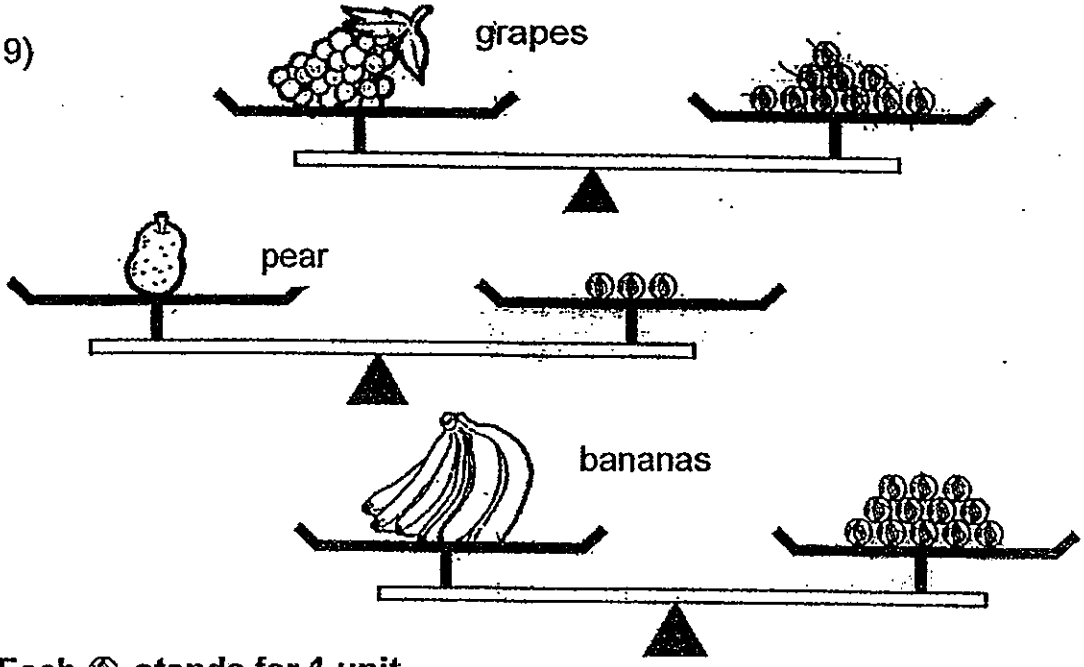

Each ⓪ stands for 1 unit.

(a) What is the total mass of the pear and the bunch of grapes?

The total mass of the pear and the bunch of grapes is _____ units.

(b) How much heavier is the bunch of bananas than the pear?

The bunch of bananas is _____ units heavier than the pear.

4

20)

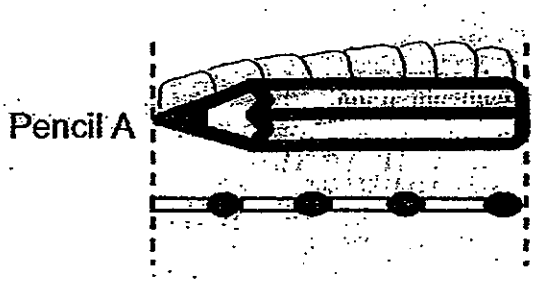

stands for 1 unit.

Pencil A is 4 units long.
Pencil B is 3 units longer than Pencil A.

(a) How long is Pencil B?

Pencil B is _____ units long.

(b) Pencil C is as long as Pencil B.
What is the total length of Pencil B and Pencil C?

The total length of Pencil B and Pencil C is_____units.

4

21)

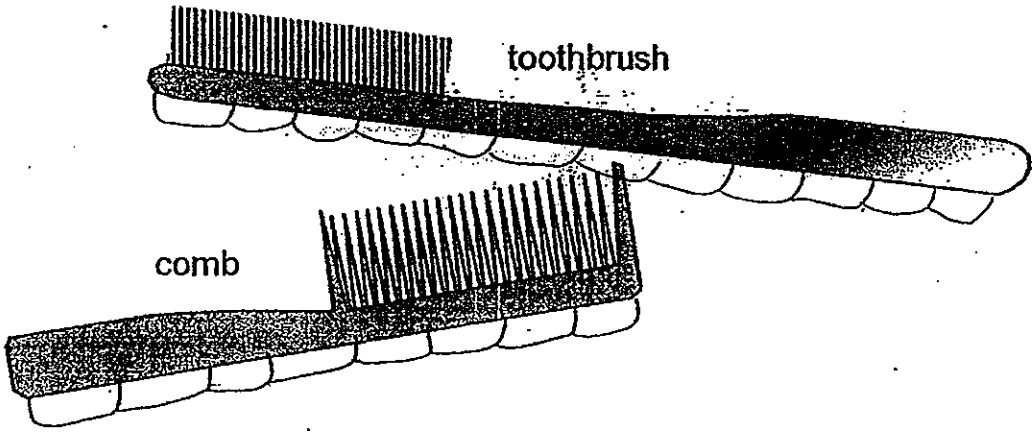

The total length of a toothbrush and a comb is 30 .
The length of the toothbrush is 18 .

(a) Find the length of the comb.

The length of the comb is _____ .

(b) How much shorter is the comb than the toothbrush?

The comb is _____ shorter than the toothbrush.

--- End of paper ---

4

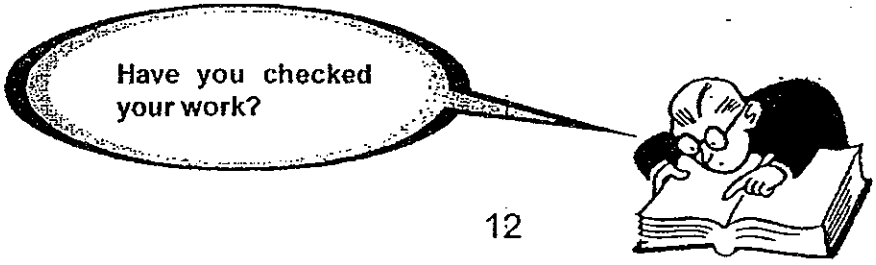

ANSWER SHEET

EXAM PAPER 2012
SCHOOL : RED SWASTIKA SCHOOL
SUBJECT : PRIMARY 1 - MATHEMATICS
TERM : REVIEW TEST 1

Q1	Q2	Q3	Q4	Q5
4	3	3	3	4

Q6. 6
Q7. 12
Q8. lighter than
Q9.
Q10. giraffes
Q11. Polar Bears
Q12. 6 units
Q13. 17 units
Q14. cat and rabbit
Q15. 4
Q16. 28
Q17. 23
Q18. a)10 units
b) 22 units
Q19. a) 13 units
b) 9 units
Q20. a) 7 units
b) 14 units
Q21. a) 12
b) 6