Maha Bodhi School

2018 Topical Review 1

P1 Mathematics

/ 30

Name: _____ ( )

Class: Primary 1 _____ Duration: 50 minutes

Date : 9 May 2018 Parent's Signature : _____

Questions 1 to 8 carry 1 mark each.
Questions 9 to 19 carry 2 marks each.
Write your answers in the boxes provided.

1.

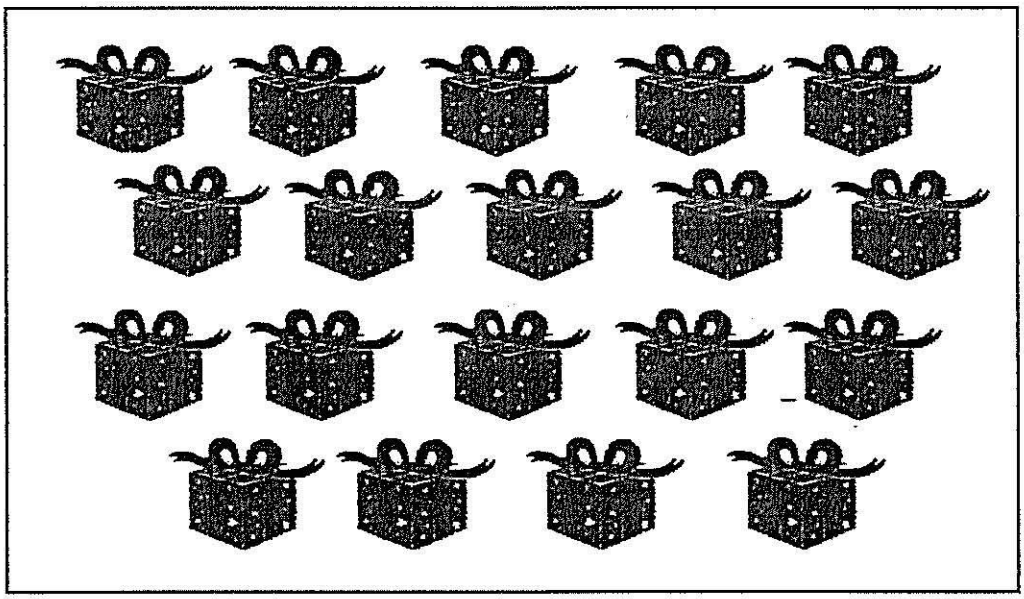

Count and write the number.

There are [ ] presents.

Marks: / 1

2.

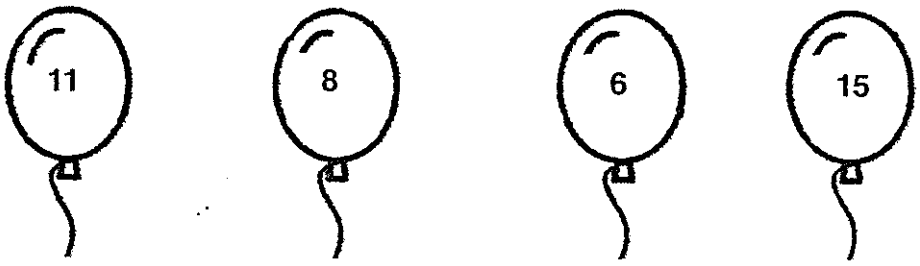

Arrange the numbers in order. Begin with the greatest number.

☐ , ☐ , ☐ , ☐

greatest

3. 4 + 13 = ☐

4. 16 - 7 = ☐

Marks: ☐/3

5. I am greater than 13 but smaller than 17. What number can I be?

I am [ ] .

6. [?] + 8 = 20

The missing number is [ ] .

7.

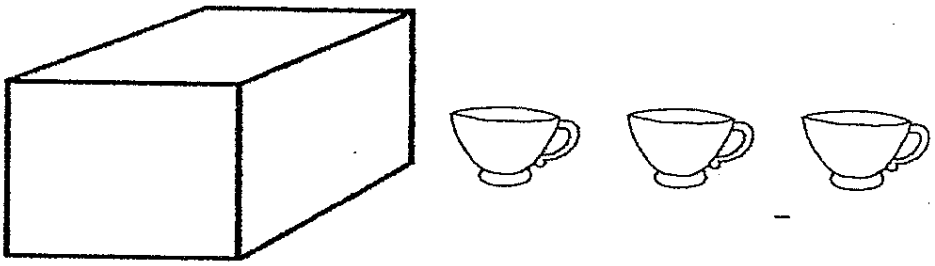

There are 11 cups inside the box.
How many cups are there altogether?

There are [ ] cups altogether.

Marks: [/ 3]

8.

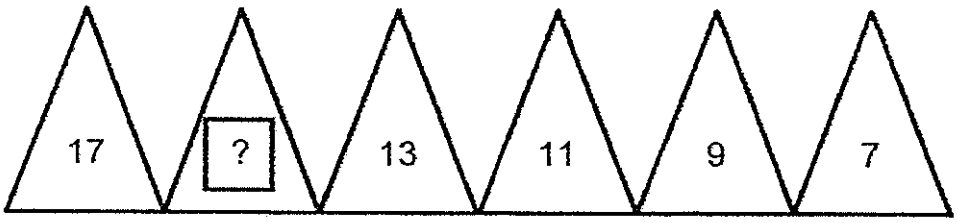

Complete the number pattern.

The missing number is ☐ .

9. Fill in the missing numbers.

19 = ☐ ten ☐ ones

10.

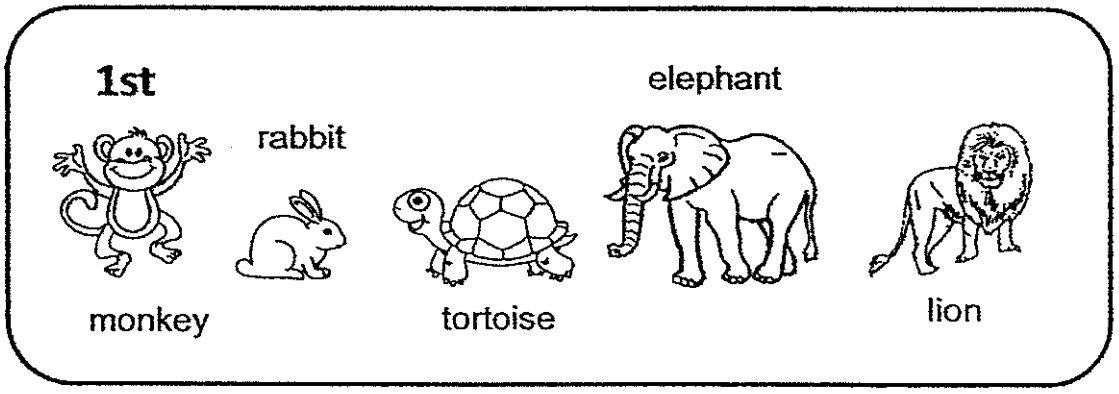

Look at the animals given below:

The lion is in the ☐ position.

Marks: ☐/5

11.

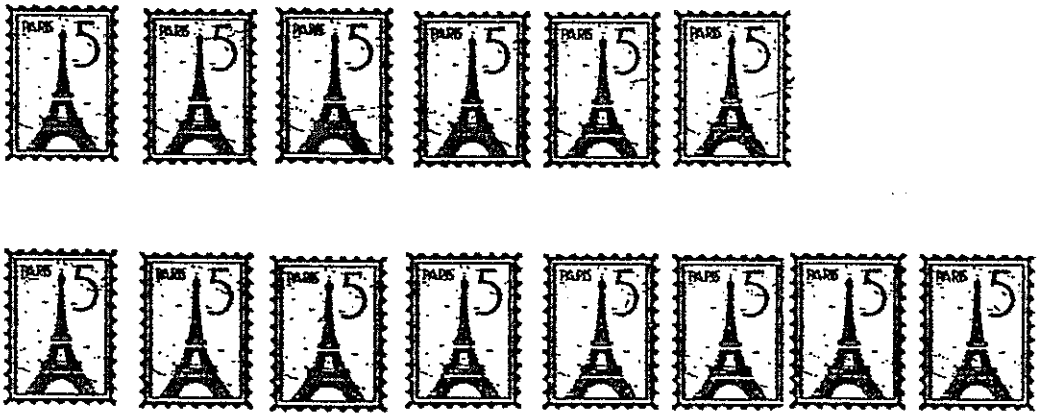

Jim has stamps. His cousin has 8 stamps.

How many stamps do they have altogether?

They have ☐ stamps altogether.

12.

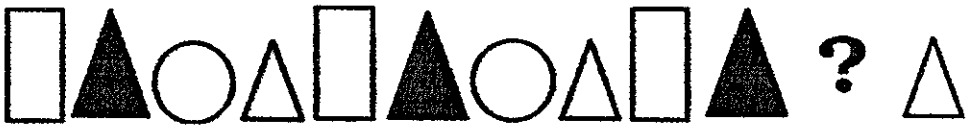

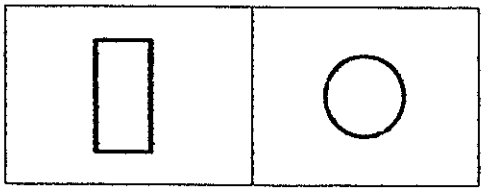

Complete the pattern. Circle the missing shape.

Marks: ☐/4

13.

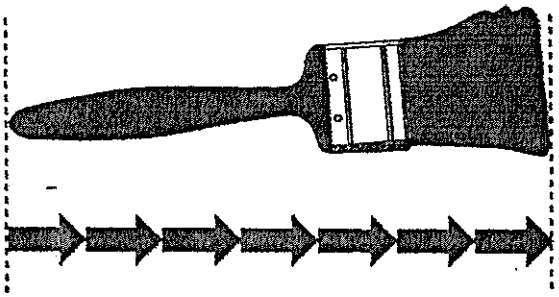

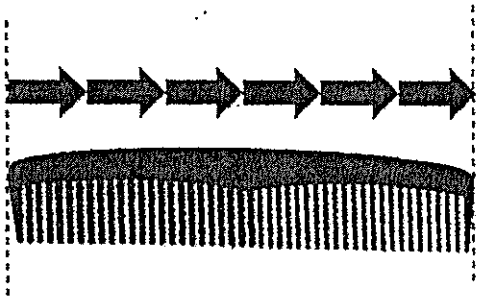

Each ➡ stands for 1 unit.

The total length of the brush and the comb is ☐ units.

14. Tom and Jerry have some lollipops.

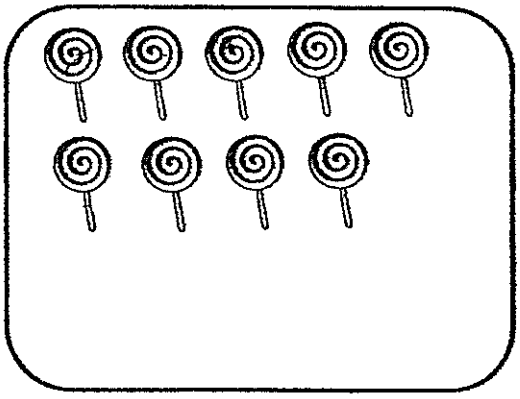

Tom

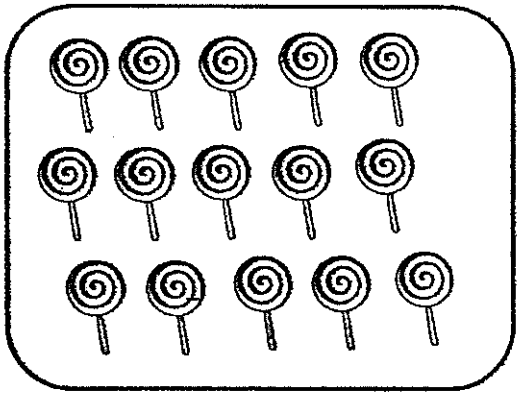

Jerry

Tom has ☐ fewer lollipops than Jerry.

Marks: ☐/4

15.

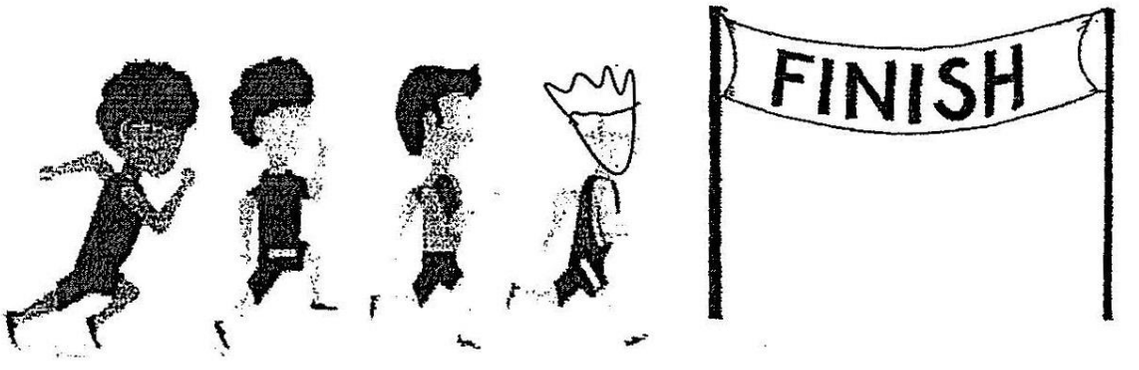

Four children are competing in a race.
Alex runs in front of **Sam.**
Dan is behind **Sam.**
John is last in the race.

☐ is first in the race.

16.

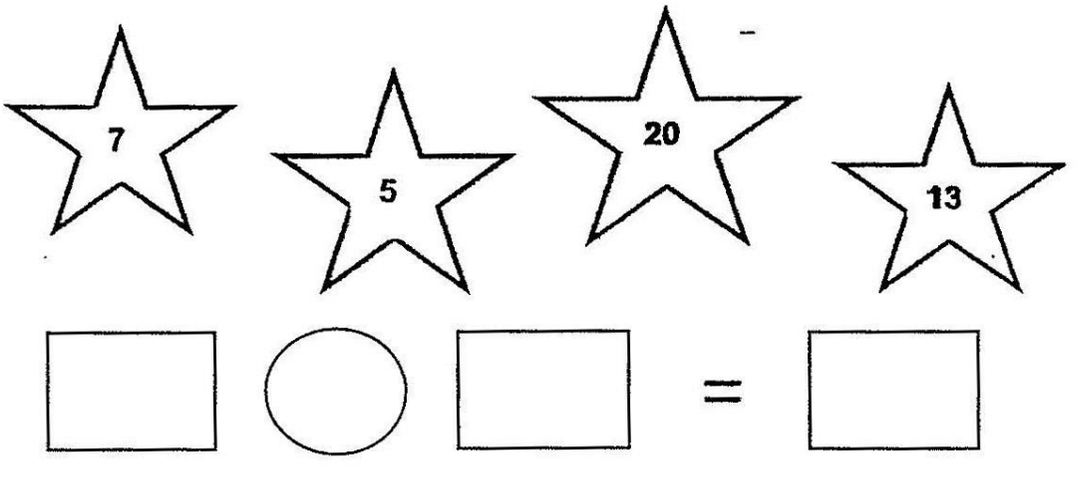

Use the following numbers to make a subtraction equation.

Each number can only be used <u>once</u>.

Marks: ☐/4

17.

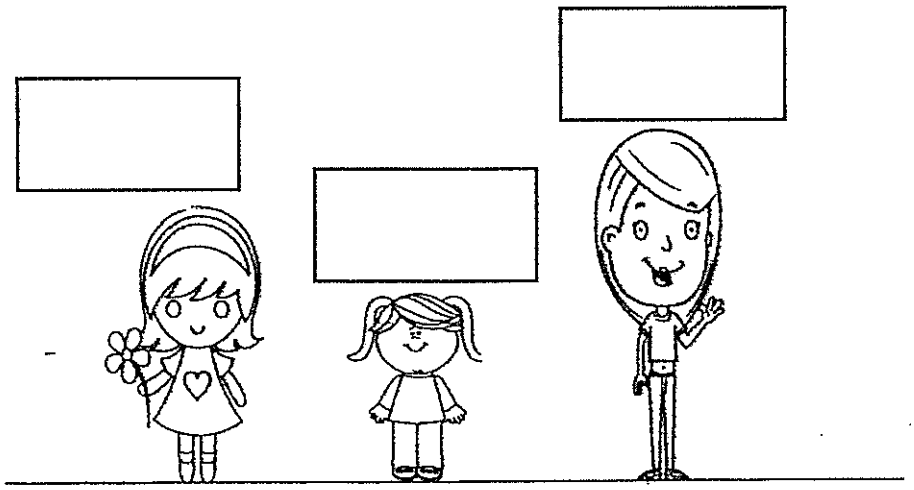

Fill in each box with the correct name.

Amy is taller than **Kim**.

Pam is the shortest.

18.

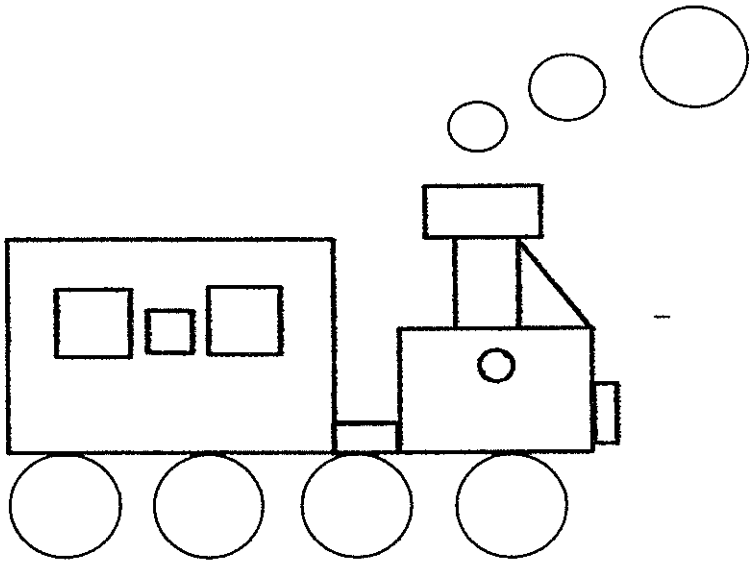

Count the shapes in the picture. Then fill in the blanks.

There are _____ more circles than squares.

Marks: ___ / 4

19. Jen baked 15 cupcakes on Thursday.

She baked 4 more cupcakes on Thursday than on Friday.

How many cupcakes did Jen bake on Friday?

Complete the equation to show the answer.

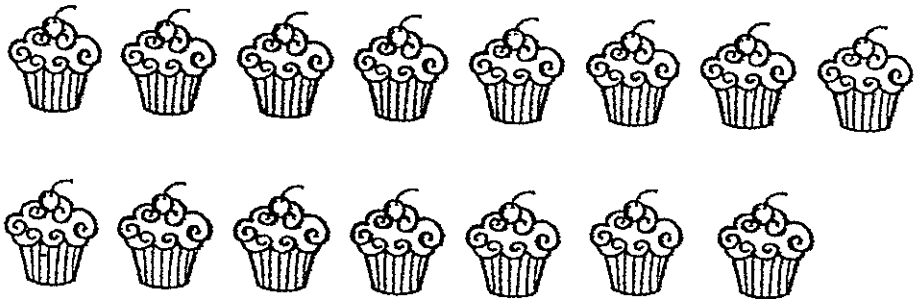

☐ ○ ☐ = ☐

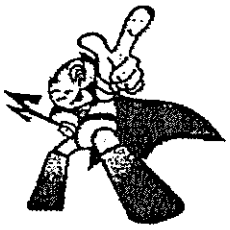

—— **End of Paper** ——

Remember to check your work! Every mark counts.

This is the property of Maha Bodhi School.

No part of this should be duplicated without the permission from Maha Bodhi School.

Marks: ☐/2