SINGAPORE CHINESE GIRLS' SCHOOL (PRIMARY)
PRIMARY 1 MATHEMATICS
TEST 3

Name: _____ ( ) Date: _____

Class: Primary 1 SY / C / G / SE / P / GR

20

_____
Parent's Signature

For each question, four options are given.
Choose the correct answer and write its number in the brackets provided.

1. 11 − 5 = _____

1) 5 2) 6
3) 16 4) 17 ( )

2. What is 8 more than 7 ?

1) 1 2) 14
3) 15 4) 16 ( )

3. _____ − 3 = 16

1) 13 2) 14
3) 18 4) 19 ( )

4. 20 − _____ = 3

1) 7 2) 17
3) 18 4) 23 ( )

5.

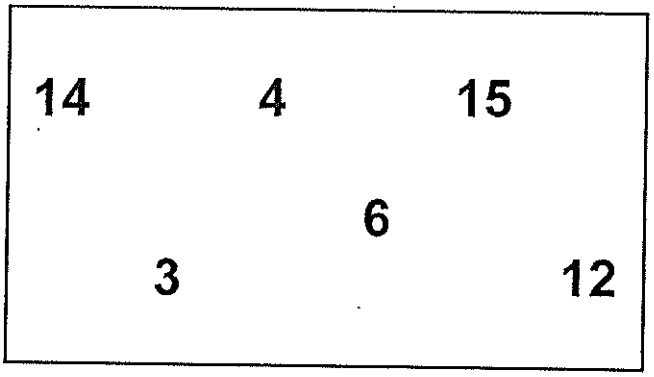

What is the **sum** of the **greatest** number and the **smallest** number in the box?

1) 11 2) 12
3) 18 4) 19 ( )

6.

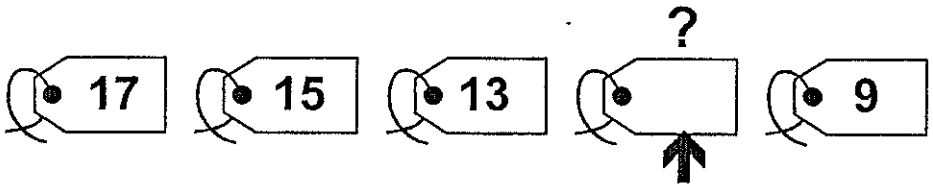

Complete the number pattern below.

7. Write + or − in the circles below.

a. 16 = 19 ◯ 3

b. 20 ◯ 16 = 4

c. 11 ◯ 11 = 0

d. 13 ◯ 5 = 18

8. Colour the bookmarks that match the number on the left.

14	20 - 6 7 + 6 9 + 5 8 - 6
8	15 - 6 4 + 4 20 - 2 11 - 3

9. Su Ling has 9 stickers.
Her friend gives her another 7 stickers.
How many stickers does Su Ling have altogether?

☐ ◯ ☐ = ☐

Su Ling has _____ stickers altogether.

10.

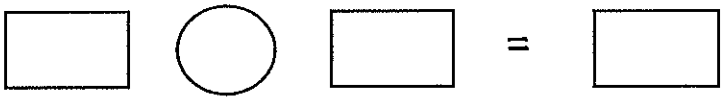

Mrs Lee bought 20 muffins.
She gave 12 of them away.
How many muffins had she left?

Mrs Lee had _____ muffins left.

11.

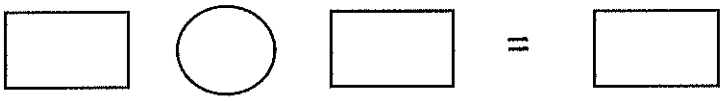

Jane gave 5 sweets to her friends.
She had 8 sweets left.
How many sweets did she have at first?

She had _____ sweets at first.

☺ Check your work ☺