ST ANDREW'S JUNIOR SCHOOL

Mathematics Topical Review 3 (2015)

Chapter 6, 8, 10 and 11

PRIMARY 2

Name: _____ ( )

Class: Primary 2 _____

Date: _____

Duration: 50 minutes

Marks: _____ / 50

Parent's signature: _____

Section A:(8 x 2 marks)

Choose the correct answers (1, 2, 3 or 4) and write it in the brackets provided.

1. Which fraction is the smallest?

(1) $\frac{3}{9}$

(2) $\frac{1}{9}$

(3) $\frac{5}{9}$

(4) $\frac{8}{9}$ ( )

2.

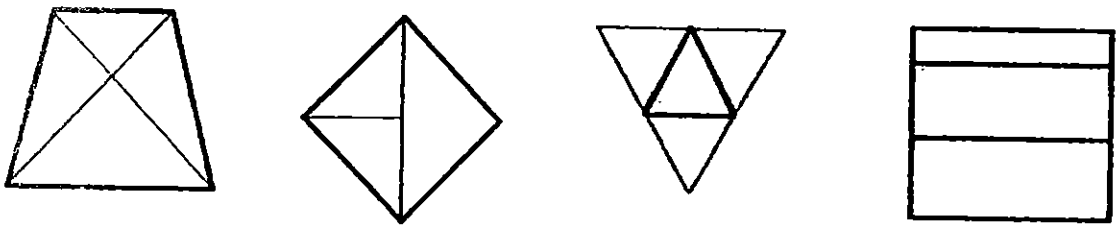

Which of the following is divided into equal parts?

(1) (2) (3) (4)

( )

3.

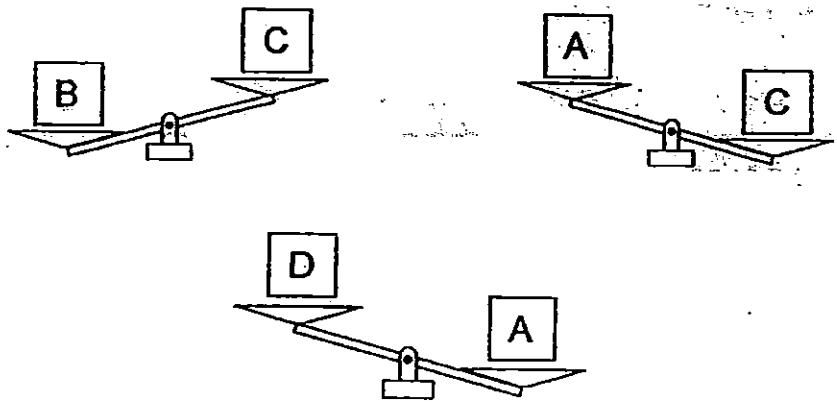

Study the pictures below carefully.

Which box is the **lightest?**

(1) A

(2) B

(3) C

(4) D ( )

4.

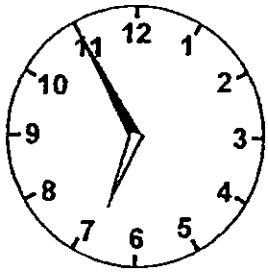

Look at the clock given below. What is the time shown on the clock?

(1) 6.55

(2) 7.11

(3) 7.55

(4) 11.35 ( )

5.

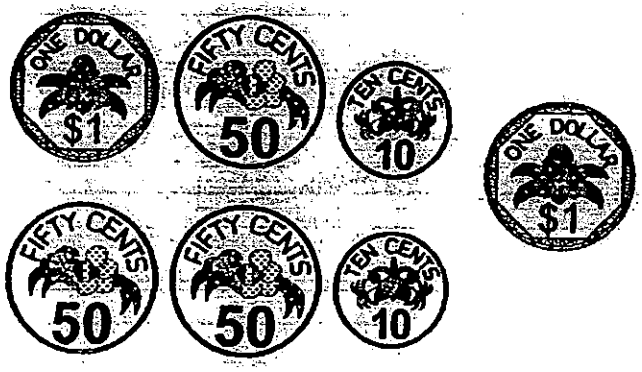

Joshua has the following coins in his wallet. How much does he have altogether?

(1) $3.60
(2) $3.70
(3) $4.60
(4) $4.70

( )

6.

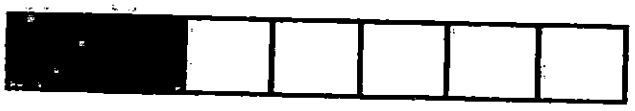

The bar is divided into equal parts.
What fraction of the figure is **unshaded?**

(1) $\frac{2}{7}$

(2) $\frac{3}{7}$

(3) $\frac{4}{7}$

(4) $\frac{5}{7}$

( )

7. $28.05 = _____ ¢

(1) 5
(2) 285
(3) 2805
(4) 2850

(

8. What time is 40 minutes after 11.00 a.m.?

(1) 10.20 a.m.
(2) 11.40 a.m.
(3) 10.20 p.m.
(4) 11.40 p.m.

(

Section B (8 x 2marks)

Show your working clearly in the space below each question and write your answers in the boxes provided.

---

9 (a) Arrange the following fractions in order. Begin with the **biggest**.

$\frac{8}{9}$, $\frac{4}{9}$, $\frac{9}{9}$, $\frac{7}{9}$ → [ ] [ ] [ ] [ ]

Biggest

(b) Arrange the following fractions in order. Begin with the **smallest**.

$\frac{1}{2}$, $\frac{1}{8}$, $\frac{1}{4}$, $\frac{1}{10}$ → [ ] [ ] [ ] [ ]

Smallest

10.

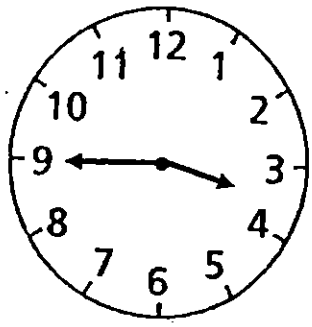

Andy started doing his homework at 3.45 p.m. He took 30 minutes to complete his work. At what time did he complete his work?

[ ] **p.m.**

11.

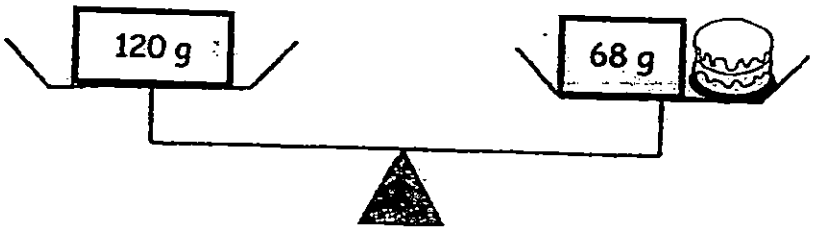

What is the mass of the piece of cake?

g

12.

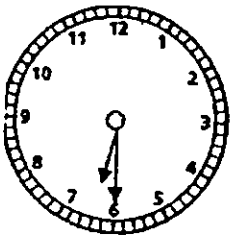

Look at the clock below.

It is 30 minutes **slow**.
What should the **actual time** on the clock be?

O'clock

13. Paul paid $36 for 4 identical bags.

How much did **each** bag cost?

$

14. _____ and $\frac{6}{10}$ make 1 whole.

15. Tom bought 3 items and spent exactly 130¢. Which **3 items** did he buy?

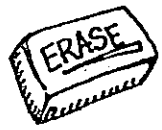	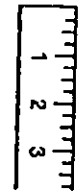	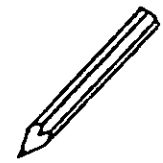	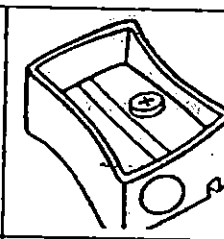
Eraser 35¢	**Ruler 55¢**	**Pencil 85¢**	**sharpener 40¢**

_____, _____, _____

16.

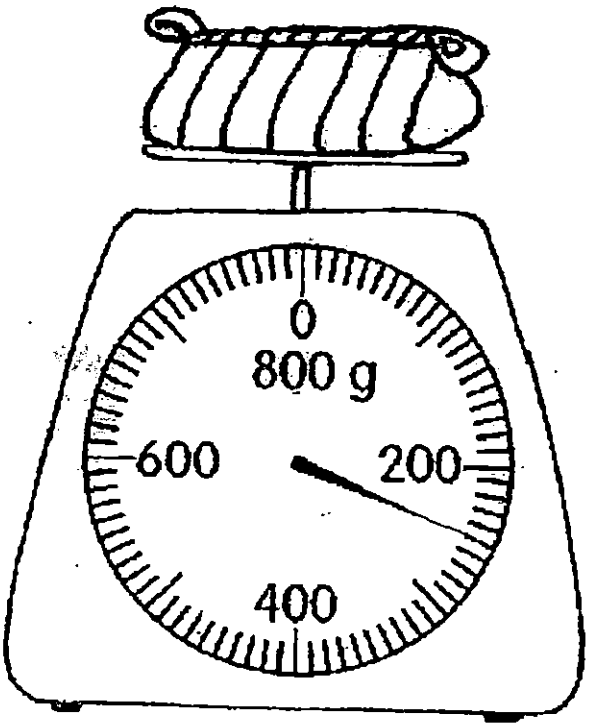

What is the mass of this pencil case?

g

Section C (2 x 3 marks and 3 x 4 marks)

Solve questions 17 to 21. Draw models for all questions.
Write the number sentences and final answers for all the questions in the spaces provided.

17.

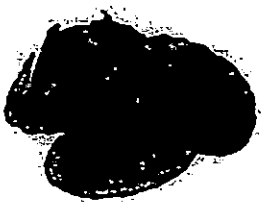

Mrs Poon bought 6 packets of cookies,

    Each packet of cookies cost $4.

    How much did Mrs Poon pay altogether? (3 marks)

_____

Mrs Poon paid _____ altogether.

18.

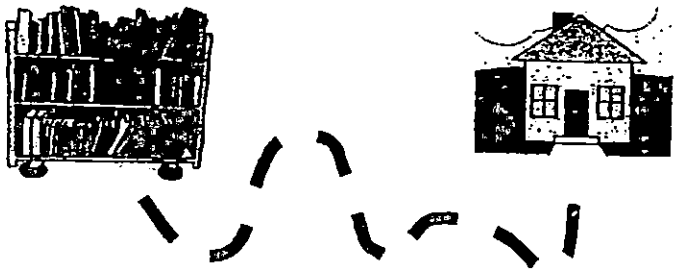

Ali, Ron and Max went home from library at the same time.
    The 3 of them reached their homes at different time.
    Ali reached home 30 minutes after Ron.
    Ron reached home 1 hour after Max.
    Max reached home at 3.30p.m. (3 marks)

    What time **did each** of them reach home? Fill in the blanks below.

Ali	Ron	Max

19. Mrs Wong bought a pizza for her family. She cut it into 8 equal slices. Mrs Wong ate 2 slices and her son ate 3 slices of the pizza.

(a)

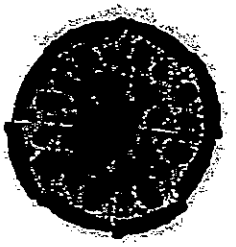

What fraction of the pizza did both of them eat altogether? (2 marks)

_____

Both of them ate_____ of the pizza.

(b)

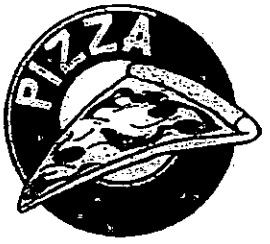

What fraction of the pizza was left? (2 marks)

_____

of the pizza was left.

20. Jane had $50. Her mother gave her $36.
She bought a storybook and had $78 left.

a)

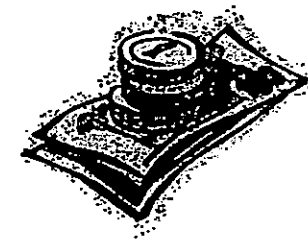

What was the total amount Jane had before she bought the storybook? (2 marks)

_____

Jane had_____ before she bought the storybook.

(b)

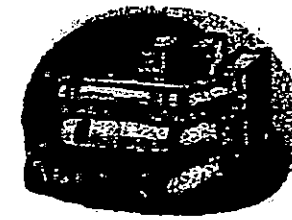

How much did the storybook cost? (2 marks)

_____

The storybook cost_____

21. Mrs Tay bought 169 ~~kg~~ g of flour.
She used some of the flour to bake cakes for her class.
She had 119 ~~kg~~ of flour left.

a)

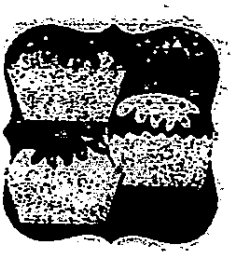

How much flour did Mrs Tay use to bake cakes? (2 marks)

_____

Mrs Tay used _____ of flour to bake cakes.

b) If Mrs Tay baked 5 cakes of the same mass.

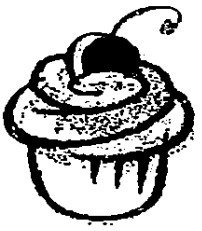

what was the mass of each cake? (2 marks)

_____

The mass of each cake was _____

End of Paper

Primary School Test Paper Singapore
Save Your Money, Save Your Time, No More Worries
Powered by www.testpaper.biz

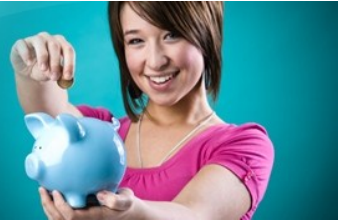

EXAM PAPER 2015
LEVEL : PRIMARY 2
SCHOOL : ST ANDREW'S JUNIOR SCHOOL
SUBJECT : MATHEMATICS
TERM : TOPICAL REVIEW THREE

Q1	Q2	Q3	Q4	Q5	Q6	Q7	Q8
2	3	4	1	2	4	3	2

Q9a. $\frac{9}{9}, \frac{8}{9}, \frac{7}{9}, \frac{4}{9}$

Q9b. $\frac{1}{10}, \frac{1}{8}, \frac{1}{4}, \frac{1}{2}$

Q10. 4.15pm.

Q11. 52g

Q12. 7.00 o'clock

Q13. $9

Q14. $\frac{4}{10}$

Q15. Ruler, eraser, sharpener

Q16. 250g

Q17. $24.00

Q18. 5 Ali ; 4.30 Ron, 3.30 Max

Q19a. $\frac{5}{8}$

Q19b. $\frac{3}{8}$

Q20a. $86 Q20b. $8

Q21a. 50g Q21b. 10g

Get PSJ Private Tutor to Guide you through Exams Now!
Contact www.privatetutor.com.sg