Rosyth School
Topical Test 1 2018
Mathematics
Primary 2

30

Name: _____

Class: Pr 2-_____ Register No.: _____ Duration: 40 min

Date: 28 February 2018 Parent's Signature: _____

Instructions to Pupils:
1. Do not open this booklet until you are told to do so.
2. Follow all instructions carefully.
3. This paper consists of 2 parts, Sections A and B.
4. ANSWER ALL THE QUESTIONS.
5. Check all answers carefully.

	Maximum Marks	Marks Obtained
Section A	**10**	
Section B	**20**	
Total	**30**	

* This paper consists of 6 printed pages altogether (including cover page).

This paper is not to be reproduced in part or whole without the permission of the Principal.

SECTION A – (5 x 2 marks)
There are 5 questions in this section.
Read the questions carefully. Choose the correct answer.
Write its number 1, 2, 3 or 4 in the brackets provided.

1) In 831, the value of the digit 8 is ☐ .

(1) 8 (2) 80
(3) 100 (4) 800 ( )

2) In 759, the digit ☐ is in the tens place.

(1) 5 (2) 7
(3) 9 (4) 50 ( )

3) Which one of the following has the smallest value?

(1) 526 (2) 256
(3) 625 (4) 265 ( )

4) 429 + 47 = ☐

(1) 382 (2) 466
(3) 476 (4) 899 ( )

5) Subtract 2 tens from 536. The answer is ☐ .

(1) 336 (2) 516

(3) 534 (4) 556 ( )

SECTION B – (10 x 2 marks)

There are 10 questions in this section.
Read the questions carefully. Write your answer in the space provided.
Please show ALL your workings clearly.

6) Write seven hundred and ninety in numerals.

☐

7) What is the number in the blank?

361 = 300 + ☐ + 1

☐

8)

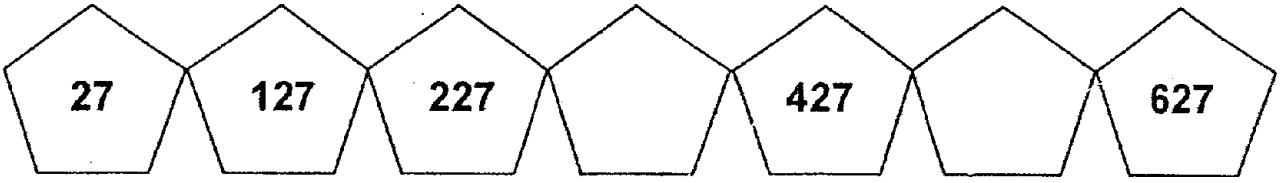

Complete the number pattern.

9) Use the three digits below to form the smallest number **between 100 and 1000.**

8	4	0

Use each digit once only.

10) Solve this addition equation.

$$\begin{array}{r} 1\ 2\ 3 \\ +\ 6\ 3\ 9 \\ \hline \\ \hline \end{array}$$

11) Solve this subtraction equation.

$$\begin{array}{r} 5\ 8\ 5 \\ -\ 1\ 6\ 7 \\ \hline \\ \hline \end{array}$$

12) Fill in the blanks.

☐	☐	6
− 3	2	4
3	1	2

13) Two numbers below give a total of 800.

284 **526** **516** **374**

The two numbers are ☐ and ☐

14) Find the difference between 970 and 269.

15)

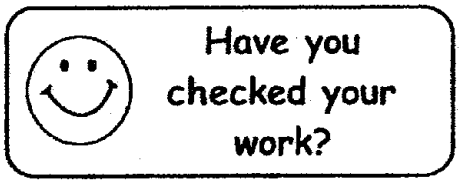

Mary baked 243 cookies on Saturday. She baked 152 cookies on Sunday.

How many cookies did she bake altogether?

-END OF PAPER-