TAO NAN SCHOOL 道南学校

SINCERITY & PERSEVERANCE

2022 PRIMARY 4 MID-YEAR EXAMINATION

Name : _____ ( )

Class : Primary 4 ( )

Parent's Signature: _____

Date: 12 May 2022

Time: 8.00 a.m. - 9.30 a.m.

Duration: 1 hour 30 minutes

SCIENCE

BOOKLET A

INSTRUCTIONS TO CANDIDATES

1. Write your name, class and register number.
2. Do not turn over this page until you are told to do so.
3. Follow all instructions carefully.
4. Answer all questions.
5. Shade your answers on the Optical Answer Sheet (OAS) provided.

More papers available at www.testpapersfree.com

Booklet A (22 x 2 marks)

For each question from 1 to 22, four options are given. One of them is the correct answer. Make your choice (1, 2, 3 or 4) and shade your answer on the Optical Answer Sheet.

(44 marks)

1.

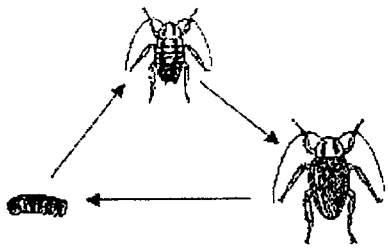

The diagram below shows the life cycle of animal X.

Which statement can be concluded based on the diagram above?

(1) Animal X has a 3-stage life cycle.

(2) Animal X has all its stages in water.

(3) The young of animal X does not feed.

(4) The young of animal X does not look like the adult.

2.

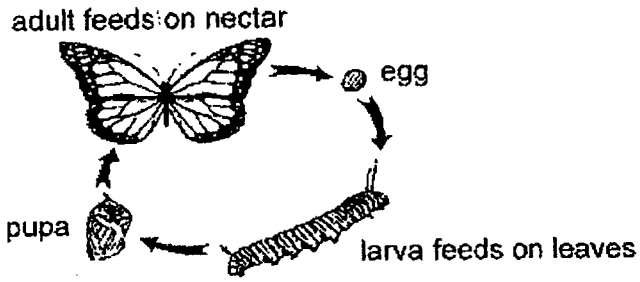

Study the diagram below.

Which stage of the life cycle of the above butterfly would cause a problem to farmers growing vegetables?

(1) egg

(2) larva

(3) pupa

(4) adult

More papers available at www.testpapersfree.com

3.

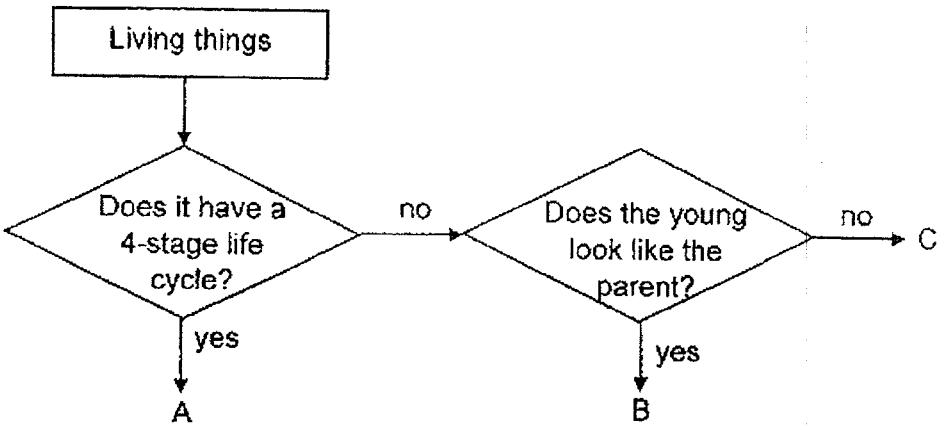

Study the flow chart below.

Which one of the followings represents living things, A, B and C?

	A	B	C
(1)	mealworm beetle	chicken	frog
(2)	mosquito	frog	chicken
(3)	frog	mosquito	mealworm beetle
(4)	chicken	frog	mosquito

More papers available at www.testpapersfree.com

4. Study the classification chart and the three living things, A, B and C.

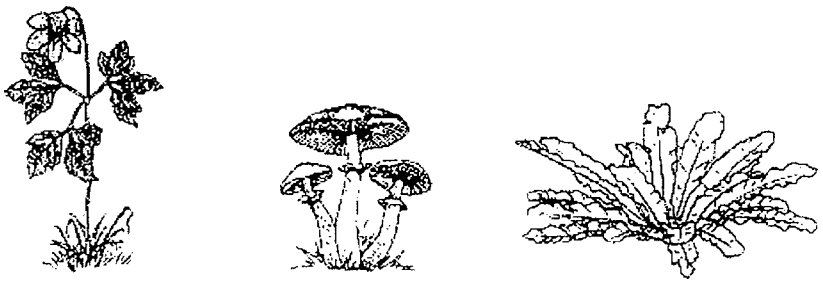

A B C

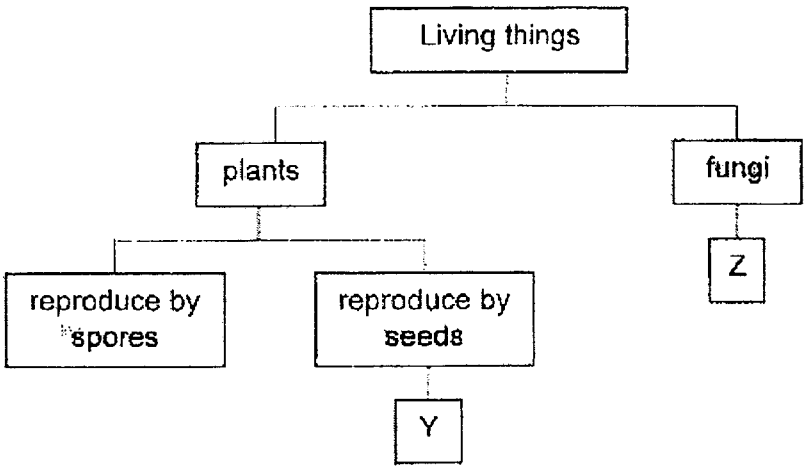

Which of the following shows the correct classification of the living things in boxes Y and Z?

	Y	Z
(1)	B	C
(2)	C	B
(3)	A	B
(4)	A	C

More papers available at www.testpapersfree.com

5.

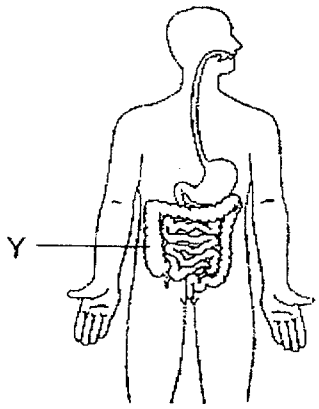

The diagram below shows the digestive system of a human.

What is the function of part Y?

(1) digests food

(2) absorbs water

(3) absorbs digested food

(4) produces digestive juice

6.

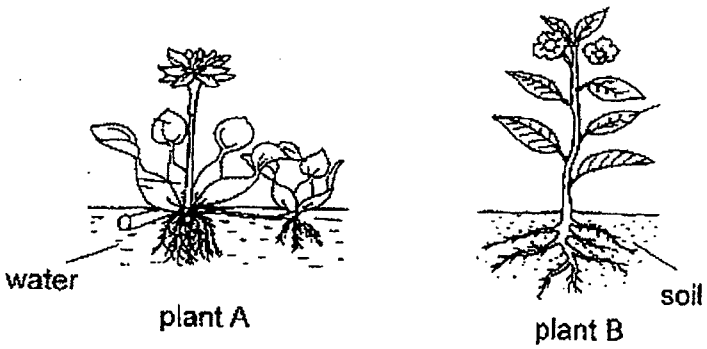

The diagrams below show two plants, A and B.

Plant A lives in water and plant B lives on land.
Which of the following is a similar function of the roots of both plants A and B?

(1) makes food for plants A and B

(2) holds plants A and B firmly to the soil

(3) holds plants A and B upright

(4) takes in water and minerals for plants A and B

More papers available at www.testpapersfree.com

7.

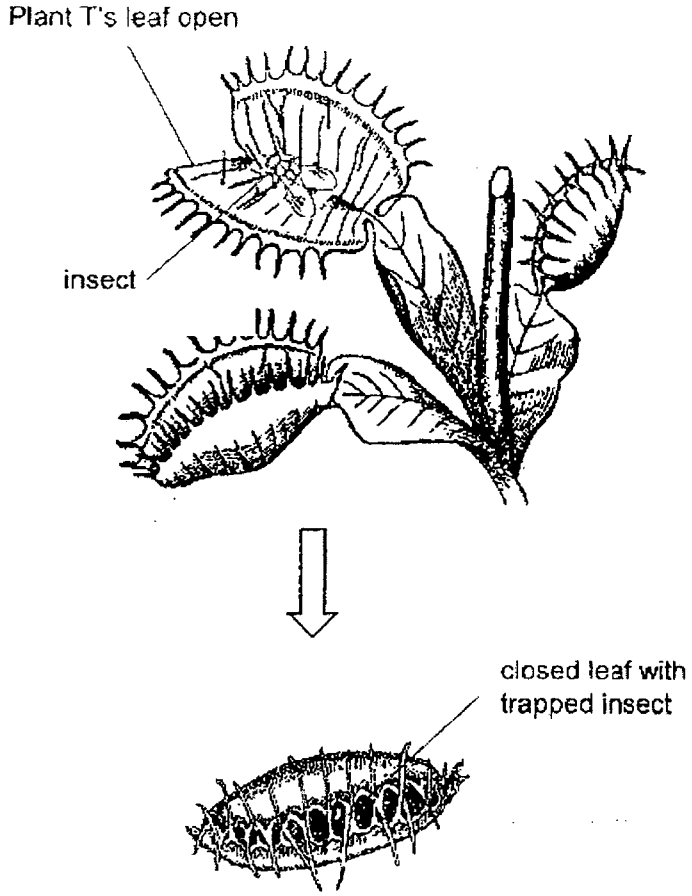

Plant T is a living thing that uses its leaves to catch insects.
Its leaf will close when an insect walks onto it as shown in the diagram below.

The closed leaf can carry out the two processes, digestion and absorption.

Which organ, in the human digestive system, has similar functions as the closed leaf of plant T?

(1) mouth

(2) gullet

(3) stomach

(4) small intestine

More papers available at www.testpapersfree.com

8.

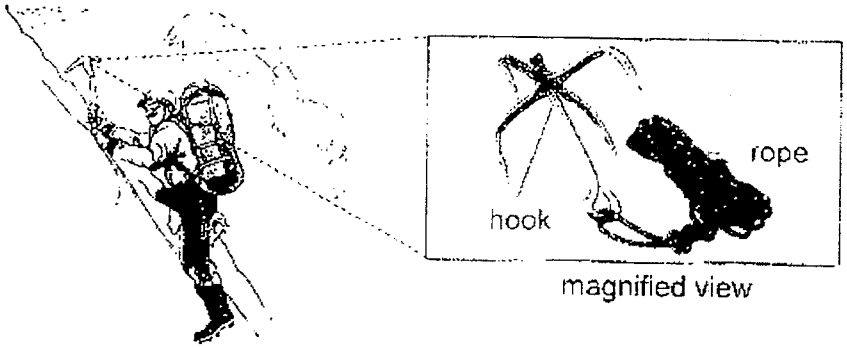

The diagram below shows a tool the mountaineers use during their attempts to climb mountains.

Which of the following shows the properties of the materials of the hook and rope necessary for the use shown above?

	hook	rope
(1)	strong	flexible
(2)	strong	can float
(3)	flexible	flexible
(4)	flexible	can float

More papers available at www.testpapersfree.com

9.

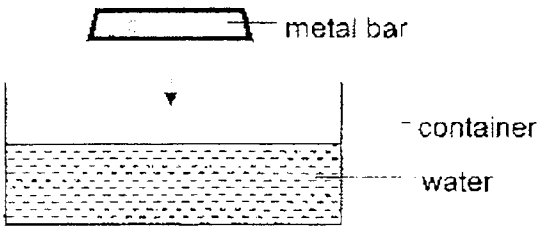

The diagram below shows a container with some water in it.

What will happen to the water level and the volume of water in the container when a metal bar is placed gently into the container of water?

	water level in the container	volume of water in the container
(1)	decrease	remain the same
(2)	decrease	increase
(3)	increase	increase
(4)	increase	remain the same

10. Study the substances, C and D, in the table below.

substance	has a definite shape	has a definite volume
C	√	√
D		√

Which of the following about substances C and D are correct?

	substance C	substance D
(1)	is a gas	is a liquid
(2)	is a solid	is a liquid
(3)	cannot be compressed	can be compressed
(4)	takes the shape of a container	does not take the shape of a container

More papers available at www.testpapersfree.com

11.

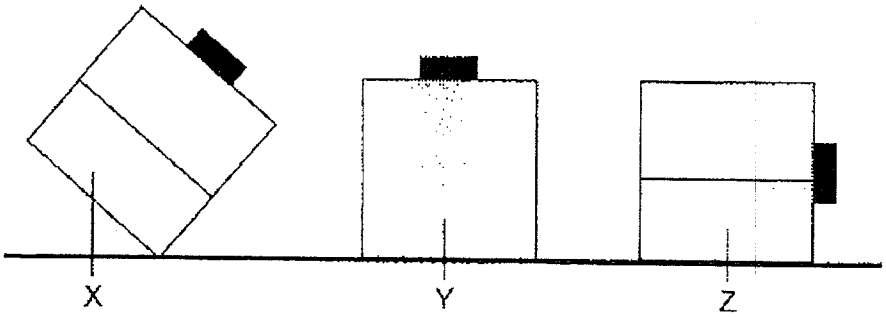

The diagram below shows three substances, X, Y and Z, in three identical containers.

Based on the diagram above, which of the sentence(s) is/are definitely correct?

A: Substance X is a solid.

B: Substance Y is a liquid.

C: Substances Y and Z have definite shape.

(1) A only

(2) C only

(3) A and B only

(4) B and C only

More papers available at www.testpapersfree.com

12.

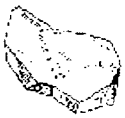

The picture below shows an object Q.

object Q

Which of the following instruments can be used to measure the volume of object Q? (The apparatus are not drawn to scale)

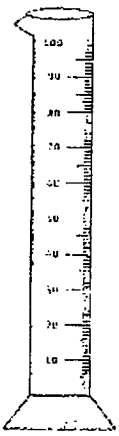

measuring cylinder
(1)

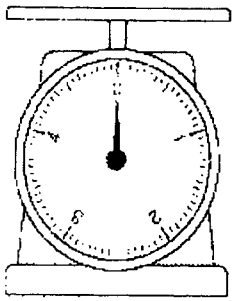

weighing scale
(2)

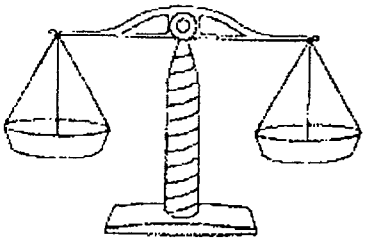

balance scale
(3)

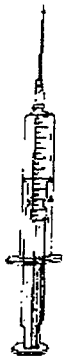

syringe
(4)

More papers available at www.testpapersfree.com

13.

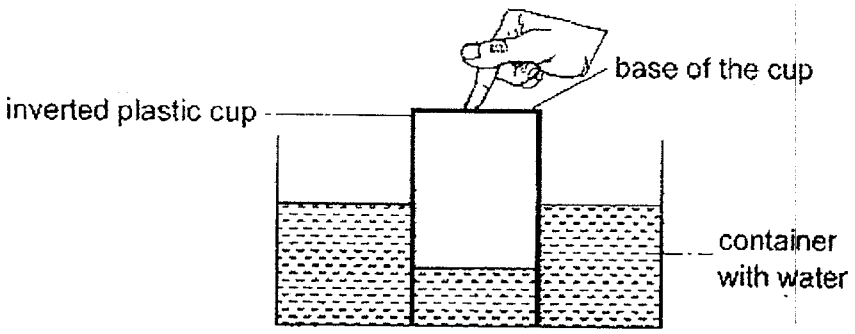

Joshua pushed an inverted plastic cup into a container of water until the mouth of the plastic cup touched the bottom of the container. He pressed the cup firmly as shown in the diagram below.

Then, Joshua poked a hole at the base of the cup. The water level in the cup rose slowly. What can Joshua do to make the water level rise faster?

(1) Press the cup harder.

(2) Seal up the hole with a tape.

(3) Remove some water from the container.

(4) Make another hole at the base of the cup.

14.

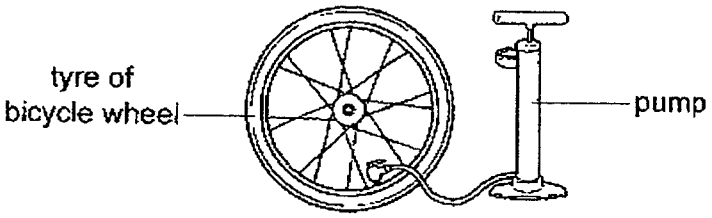

Jack filled the tyre of his bicycle wheel with air using a pump as shown below.

Even though the tyre looks inflated, Jack could pump in another four more pumps of air. Which properties of air allowed him to pump more air into the tyre?

(1) Air has mass.

(2) Air can be compressed.

(3) Air has a definite shape.

(4) Air has a definite volume.

More papers available at www.testpapersfree.com

15.

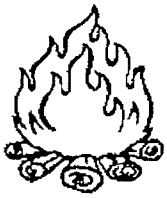

Which of the following is a source of light?

fire

(1)

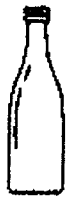

glass bottle

(2)

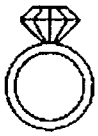

diamond ring

(3)

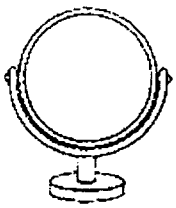

mirror

(4)

More papers available at www.testpapersfree.com

16.

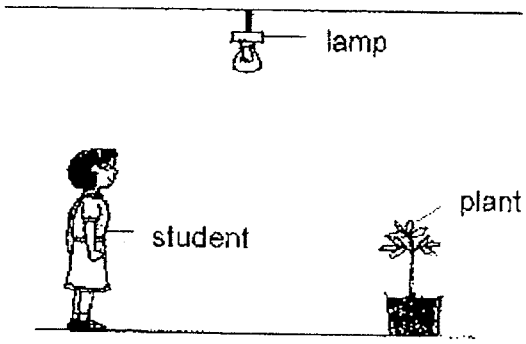

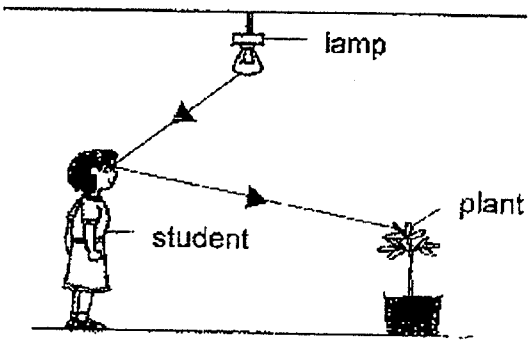

Study the diagram below.

Which of the following shows the path of light that makes it possible for the student to see the plant when the lamp is switched on?

(1)

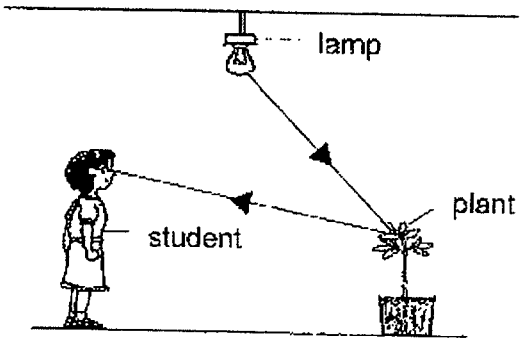

(2)

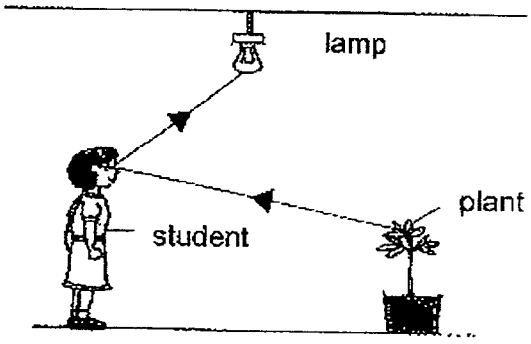

(3)

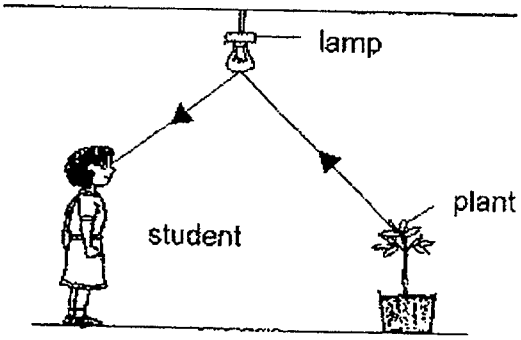

(4)

More papers available at www.testpapersfree.com

17.

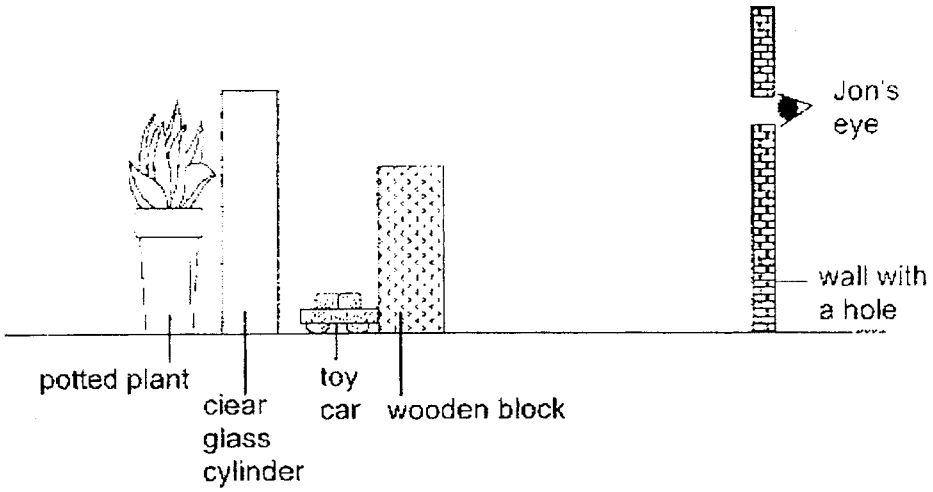

In a lit room, Jon tried to peep through a hole to look at the items on the other side of the wall as shown below.

Besides the wooden block, what other item(s) could he see through the hole?

(1) clear glass cylinder only

(2) toy car and clear glass cylinder only

(3) clear glass cylinder and potted plant only

(4) toy car, clear glass cylinder and potted plant

More papers available at www.testpapersfree.com

18.

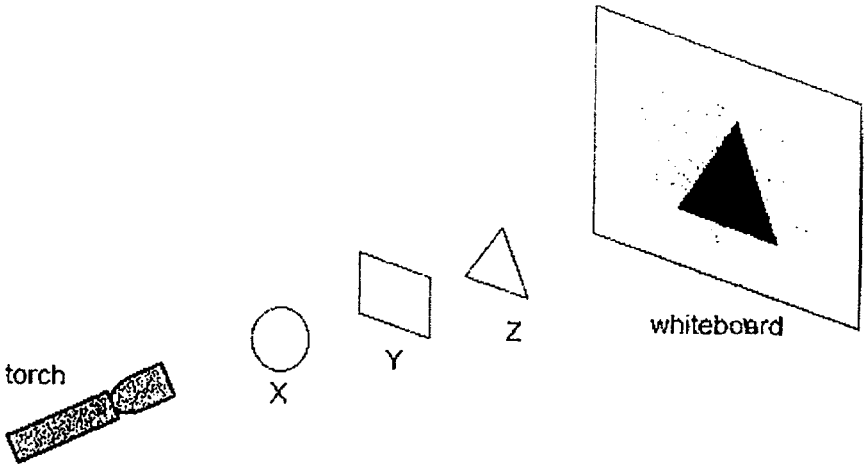

A torch and three objects, X, Y and Z, of equal heights were arranged in a straight line in front of a whiteboard as shown below.

What property should objects X, Y and Z have in order to cast the shadow shown on the whiteboard?

	allows no light to pass through	allows some light to pass through	allows most light to pass through
(1)	X	Y	Z
(2)	X	Z	Y
(3)	Z	X	Y
(4)	Z	Y	X

More papers available at www.testpapersfree.com

19.

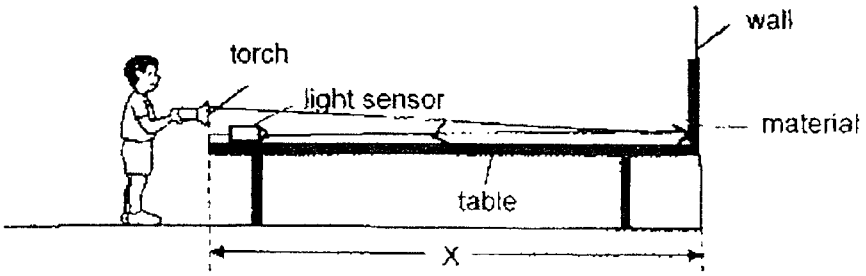

The diagram below shows an experiment Jack conducted in a dark room.

Jack wanted to find out which material, S, T, U and V, could reflect the most light. His results are shown below.

Material	S	T	U	V
light sensor reading (unit)	500	1000	1500	800

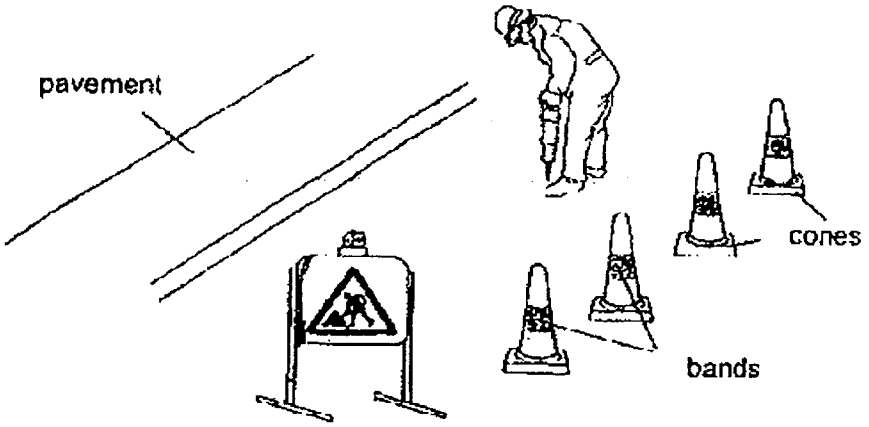

Traffic cones are used to block off the road at a road construction site as shown in the diagram below.

These cones have reflective bands to alert drivers of dangers from afar.

Based on Jack's results, which material should be used to make the reflective bands on the cones?

(1) S

(2) T

(3) U

(4) V

More papers available at www.testpapersfree.com

20. Xavier shone a torch at solid X which was placed at different positions as shown in diagrams A and B below.

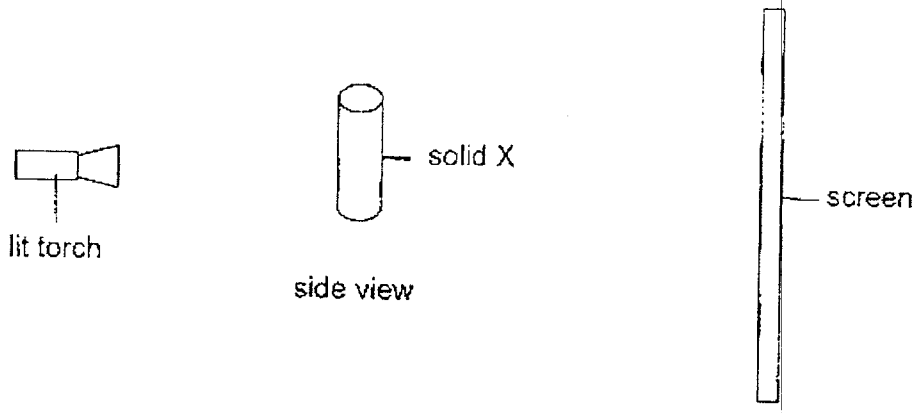

diagram A

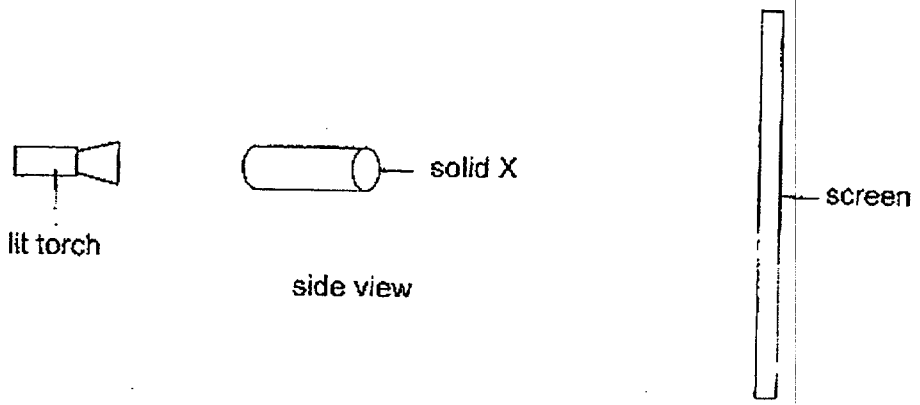

diagram B

Which of the following shadows can be formed by solid X?

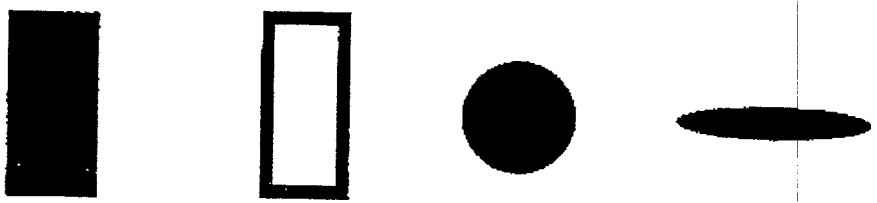

A B C D

(1) A and C

(2) A and D

(3) B and C

(4) B and D

More papers available at www.testpapersfree.com

21.

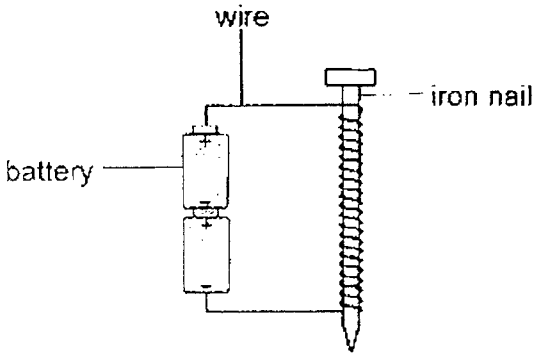

The diagram below shows an electromagnet.

Which of the following can increase the strength of the electromagnet?

(1) Use a longer nail.

(2) Remove one battery.

(3) Increase the number of turns of wire around the nail.

(4) Increase the length of wire, keeping the number of turns around the nail the same

22.

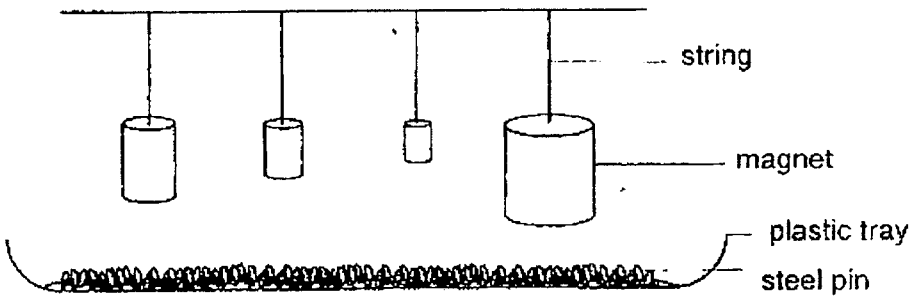

Mr Tan carried out the following experiment to find out how the size of a magnet affects the number of pins it could attract.

The pins were distributed evenly on the tray.

However, Mr Tan realised his experiment was unfair.

Which of the following variable should he have kept the same?

(1) size of magnets

(2) length of strings

(3) number of steel pins attracted

(4) distance between the base of the magnets and steel pins

End of Booklet A

More papers available at www.testpapersfree.com

TAO NAN SCHOOL 道南学校

SINCERITY & PERSEVERANCE

2022 PRIMARY 4 MID-YEAR EXAMINATION

Name : _____ ( )

Date: 12 May 2022

Class : Primary 4 ( )

Time: 8.00 a.m. – 9.30 a.m.

Parent's Signature : _____

Duration: 1 hour 30 minutes

SCIENCE

BOOKLET B

INSTRUCTIONS TO CANDIDATES

1. Write your name, class and register number.
2. Do not turn over this page until you are told to do so.
3. Follow all instructions carefully.
4. Answer all questions.
5. Write your answers in the booklet.

Booklet A	44
Booklet B	36
Total	80

More papers available at www.testpapersfree.com

Booklet B (36 marks)

For questions 23 to 34, write your answers clearly in this booklet.

The number of marks available is shown in brackets [ ] at the end of each question or part question.

(36 marks)

---

23. Jiayi indicated the characteristics of animals, P, Q, R and S, with a (√) as shown in the table below.

Animals	has scales	has hair	has six legs	lives in water	lives on land
P	√				√
Q			√		√
R		√			√
S				√	√

Use the information above to match against the animals in the table below. Fill in P, Q, R or S in the correct box. [2]

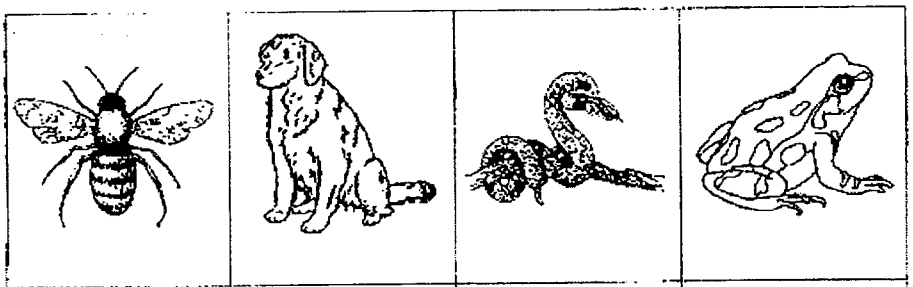			
bee	dog	tree snake	frog

Score	/ 2

More papers available at www.testpapersfree.com

24. Peter wanted to find out if the amount of water affects the growth of bread mould. The table below shows the different types of bread which were placed under different conditions.

set-up	type of bread	amount of water sprinkled on the bread (ml)	location of bread
A	white bread	0	in the cupboard
B	wholemeal bread	5	in the cupboard
C	white bread	5	in the cupboard
D	white bread	10	in the freezer
E	wholemeal bread	10	in the freezer

(a) Which two set-ups, A, B, C, D or E, should Peter use to conduct the experiment fairly? [1]

_____

(b) What should Peter be observing to make a conclusion on the experiment? [1]

_____

_____

(c) Besides water, what else must be present for the mould to grow? [1]

_____

Score / 3

More papers available at www.testpapersfree.com

25.

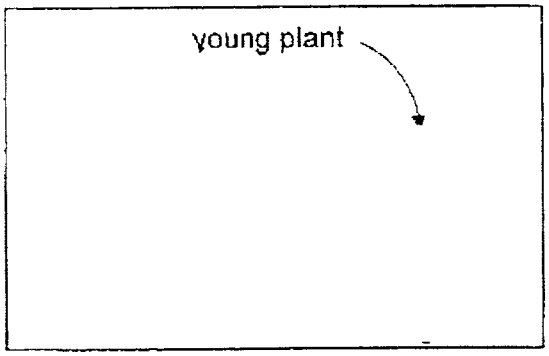

The diagram below shows part of the life cycle of a mango plant.

(a) Complete the life cycle of the mango plant above. [1]

(b) At which stage(s) of the life cycle of the mango plant can it make its own food? Explain why. [1]

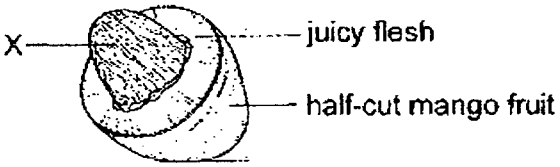

The picture below shows a half-cut mango fruit.

(c) Identify X and explain its function. [1]

Score	/ 3

More papers available at www.testpapersfree.com

26.

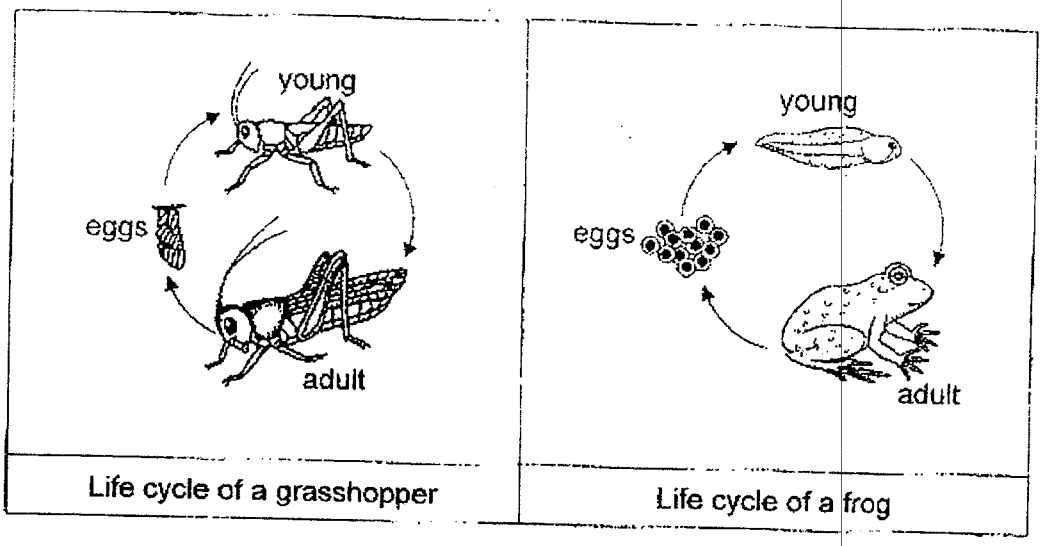

Study the life cycle of the grasshopper and the frog as shown below.

Life cycle of a grasshopper | Life cycle of a frog

(a) State two similarities between the life cycle of the grasshopper and the frog. [2]

similarity 1: _____

_____

similarity 2: _____

_____

(b) State one difference between the life cycle of the grasshopper and the frog. [1]

_____

_____

(c) What is the reason that the grasshoppers and the frogs both lay many eggs? [1]

_____

_____

Score	/ 4

More papers available at www.testpapersfree.com

27.

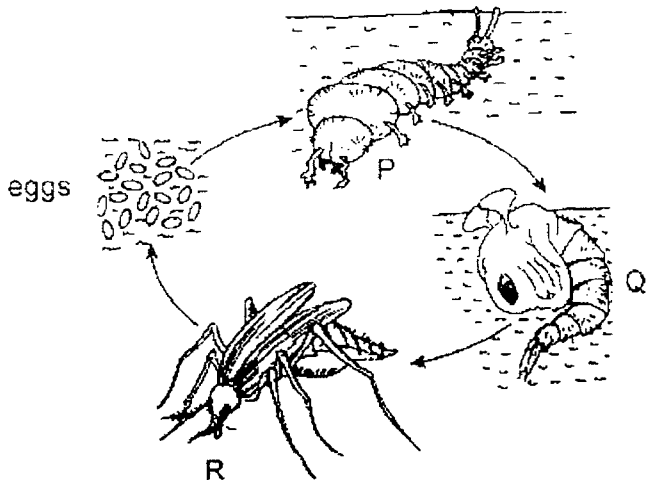

The diagram below shows the life cycle of a mosquito.

(a) State one difference between the characteristics of P and R. Do not compare the number of legs and their size. [1]

_____

_____

(b) Samy noticed that there are mosquitoes breeding in the drain of his house. He poured a layer of oil over the water in the drain. Which stage(s), P, Q or R is/are Samy trying to get rid of? [1]

_____

Score	/ 2

More papers available at www.testpapersfree.com

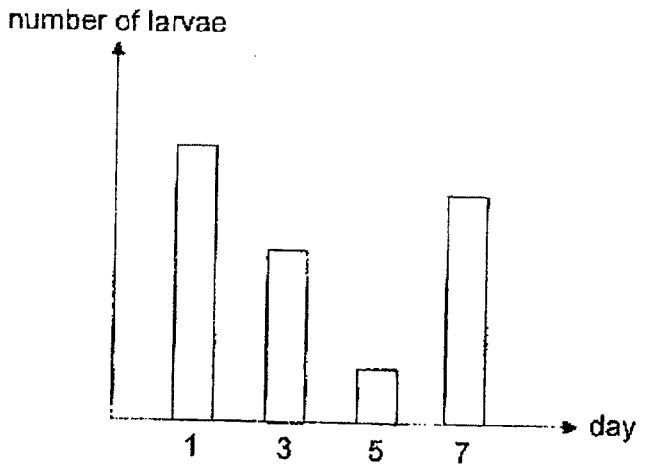

Samy caught some Aedes mosquito larvae and observed them for 7 days. He provided the larvae with enough food and water to ensure their survival during his experiment. The bar graph below shows the number of larvae over the 7 days.

(c) Give a possible reason for the decrease in the number of mosquito larvae from day 1 to day 5, assuming that none of the larvae died during his experiment. [1]

(d) The number of mosquito larvae increased on day 7 even though Samy did not add any larvae to his experiment. Give a possible reason for the increase. [1]

Score / 2

More papers available at www.testpapersfree.com

28.

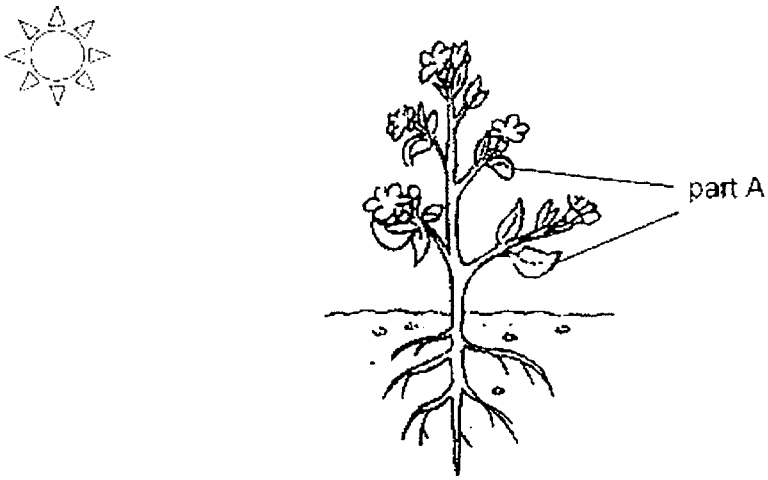

The diagram below shows a plant that is watered daily.

(a) Identify part A: _____ [1]

Later, many caterpillars were found on the plant. They ate up part A of the plant and the plant soon died.

(b) Explain why without part A, the plant would die. [1]

_____

_____

Score	/ 2

More papers available at www.testpapersfree.com

29.

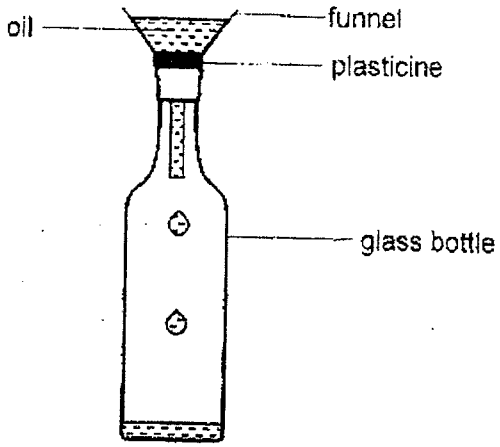

Thomas poured some oil into a glass bottle using a funnel as shown in the diagram below.

(a) Thomas noticed that the oil flowed into the glass bottle very slowly and then stopped flowing after some time. Explain why the oil stopped flowing. [2]

(b) Without using additional apparatus and without damaging the glass bottle, what could Thomas do to make the oil flow faster into the glass bottle? [1]

Score / 3

More papers available at www.testpapersfree.com

30.

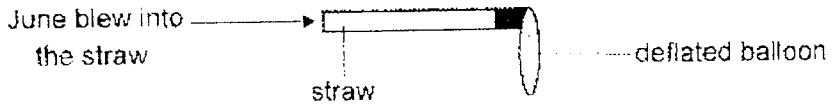

June tied a deflated balloon to one end of a straw as shown in the diagram below.

(a) What would happen to the balloon when June blew into the straw? [1]

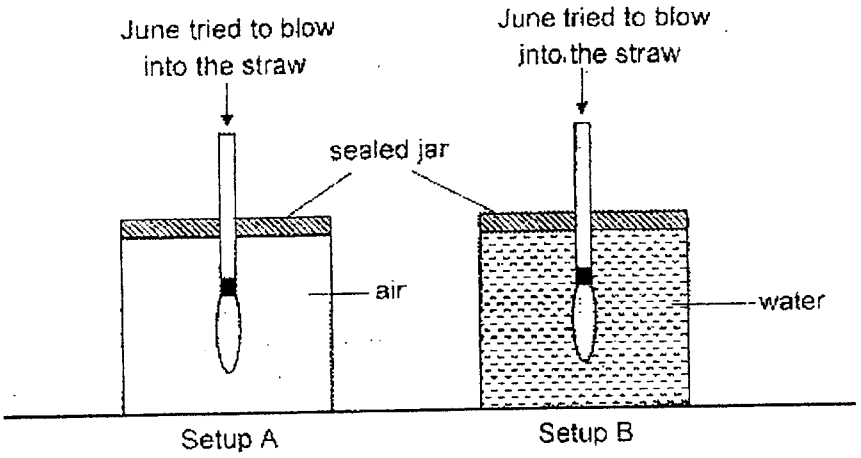

June then inserted the straw with the deflated balloon into a jar filled with air as shown in Setup A and she tried to blow into the straw. She repeated the same steps in the jar filled with water as shown in Setup B.

(b) What is the difference in the size of the balloon between setup A and B? [1]

(c) Explain the difference you have stated in (b). [2]

Score /4

More papers available at www.testpapersfree.com

31. Joyce placed four objects on the floor in a dark room.

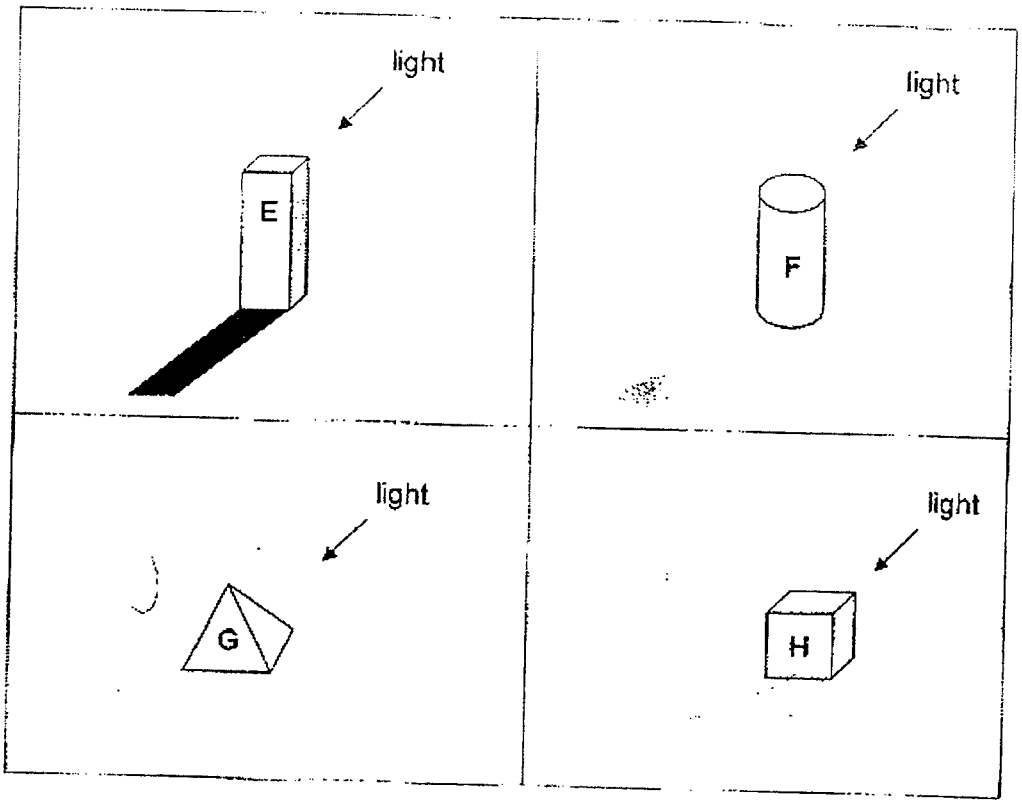

The diagrams below show the observations made when the same light source was shone on the objects E, F, G and H.

Based on the observations made, classify objects E, F, G and H, and write them under the correct headings in the table below. [2]

allows most light to pass through	allows some light to pass through	allows no light to pass through

Score / 2

More papers available at www.testpapersfree.com

32.

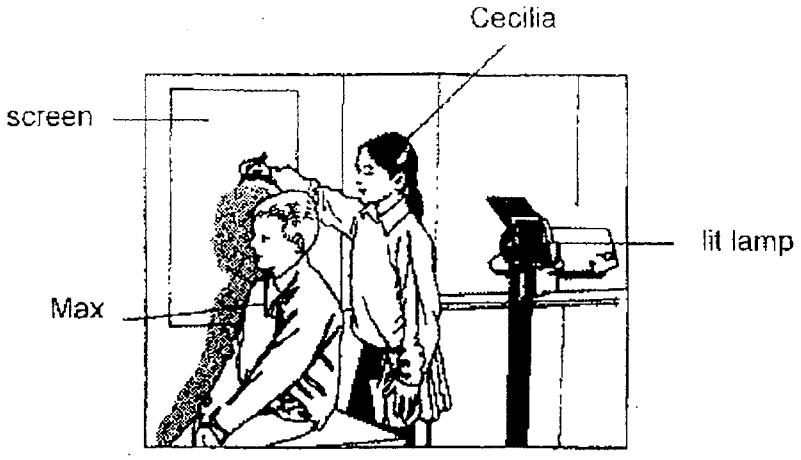

Cecilia wanted to investigate how the positions of the lit lamp and Max affect the size of the shadow formed on the screen.

She conducted her experiment as shown below and outlined Max's shadow.

without moving the screen suggest two ways for Cecilia to get a bigger shadow of Max. [2]

(i) _____

_____

(ii) _____

_____

Score / 2

More papers available at www.testpapersfree.com

33.

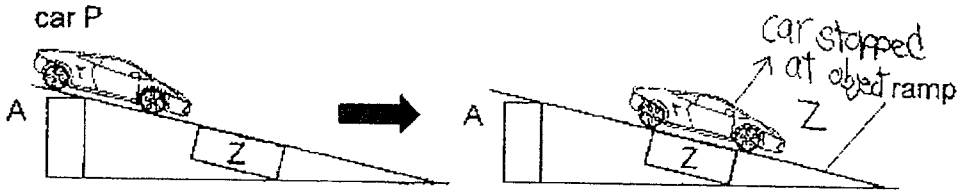

Raja released car P made of iron at A on a wooden ramp with object Z attached to the underside of the wooden ramp. His observation is shown below.

test 1

observation made at the end of the experiment

(a) (i) Based on the observation made, what could object Z be? [1]

_____

(ii) Explain why car P stopped above object Z. [1]

_____

_____

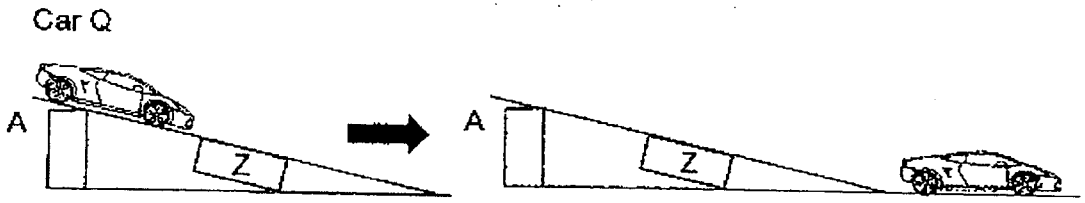

Raja replaced car P with car Q and released it on the same wooden ramp. His observation is shown below.

test 2

observation made at the end of the experiment

(b) State one material that car Q could be made of. [1]

_____

Score	/ 3

More papers available at www.testpapersfree.com

34.

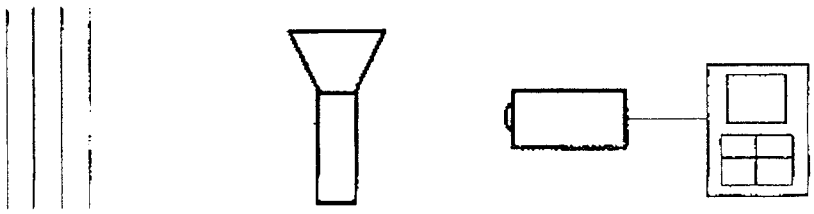

Jill wanted to conduct an experiment to measure how the number of sheets of wrapping paper affects the amount of light passing through them.

She was given the following items as shown below.

4 sheets of wrapping paper | torch | light sensor connected to datalogger

Listed below are steps A, B, C and D to be carried out in the experiment, but they are not in the correct order.

A Shine the lit torch at the light sensor at a certain distance away.

B Repeat the earlier steps using 2, 3, then 4 sheets of wrapping paper and record the results.

C Measure the amount of light passing through the wrapping paper using the datalogger.

D Place a sheet of wrapping paper between the torch and the light sensor.

(a)

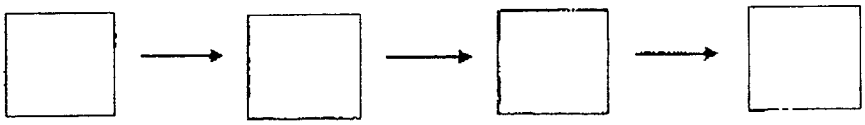

What is the correct order of the steps she should take to carry out her experiment? Write down A, B, C and D in the boxes below. [1]

(b) State two variables which must be kept constant for the experiment to be a fair test. [2]

(i) _____

(ii) _____

Score 3

More papers available at www.testpapersfree.com

After conducting the experiment, the table below shows the results that she obtained.

Number of sheets of wrapping paper	Amount of light (unit)
0	80
1	50
2	20
3	0
4	0

(c) Besides making changes to the wrapping paper, suggest another change to the set-up that could allow light to pass through 4 sheets of wrapping paper. [1]

_____

_____

End of Paper

Score / 1

More papers available at www.testpapersfree.com

More papers available at www.testpapersfree.com

SCHOOL : TAO NAN PRIMARY SCHOOL

LEVEL : PRIMARY 4
SUBJECT : SCIENCE
TERM : 2022 SA1

SECTION A

Q 1	Q2	Q3	Q4	Q5	Q6	Q7	Q8	Q9	Q10
1	2	1	3	2	4	4	1	4	2

Q 11	Q12	Q13	Q14	Q15	Q16	Q17	Q18	Q19	Q20
1	1	4	2	1	2	3	4	3	1

Q 21	Q22
3	4

More papers available at www.testpapersfree.com

Name: _____

2022 P4 Science MYE Booklet B (Suggested Answer for Students)

Qn	Suggested Answer
23	

Animals	Animal
Q	bee
R	dog
P	tree snake
S	frog

Qn	Suggested Answer
24a	Bread A and C
b	He should be observing for the presence/amount of mould.
c	warmth, air
25a	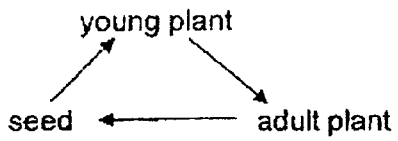
b	Adult and young stage. The plant has leaves to make food.
c	Seed. It helps the plant to reproduce.
26a	Both have an egg stage / a young stage / an adult stage. Both are a 3-stage life cycle.
b	The young of a frog does not resembles the adult but the young of the grasshopper resembles the adult.
c	To increase the chance of the eggs **hatching / growing into adult.**
27a	The larva lives in the water but the adult mosquito lives on land. The adult mosquito has wings but the larva does not.
b	P and Q
c	Most/Some of the larvae have turned into pupae or/and adult.
d	The adult mosquitos reproduced.
28a	Leaves

More papers available at www.testpapersfree.com

b	Without leaves/Part A, the plant would not be able to make food/ carry out gaseous exchange.
29a	The air in the bottle occupies space (cause) and could not be compressed any further (effect).
b	Lift the funnel higher.
30a	The balloon would be inflated.
b	The size of the balloon in setup B is smaller.
c	In setup A, air can enter the balloon because the air in the jar can be compressed. In setup B, the air cannot enter the balloon because the water has a definite volume and so cannot be compressed.
31	**allows most light to pass through**: G **allows some light to pass through**: F & H **allows no light to pass through**: E
32	Move the lamp nearer to Max/ the screen. (Moving light source) Move Max nearer to lamp/ Move Max further from the screen. (Moving object)
33a(i)	Magnet
(a)(ii)	Iron is a magnetic material. Hence, it can be attracted by the magnet, Z.
b	Wood/ plastic/ ceramic
34a	A, D, C, B or D, A, C, B
b	Some possible answers: Distance between torch and wrapping paper/ wrapping paper and light sensor/ torch and light sensor. Intensity of light Thickness of wrapping paper
c	Move the torch closer to the wrapping paper

More papers available at www.testpapersfree.com

More papers available at www.testpapersfree.com