CHIJ ST NICHOLAS GIRLS' SCHOOL
PRIMARY (2) MATHEMATICS 2012

TOPICAL REVIEW (2)

50

Name: _____ ( ) Date: _____

Class: Primary 2 ( ) Parent's Signature: _____

Section A (12 X 2 marks = 24 marks)
Read each question carefully. For each question, choose the correct answer and write its number (1, 2, 3 or 4) in the brackets provided.

Working

1.

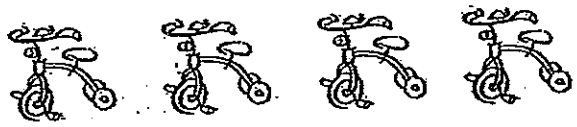

A tricycle has 3 wheels
4 tricycles have _____ wheels

(1) 3 (2) 4
(3) 7 (4) 12 ( )

2. 5 + 5 + 5 + 5 + 5 + 5 is the same as _____.

(1) 5 groups of 5 (2) 6 groups of 5
(3) 5 x 5 (4) 25 ( )

3. Which one of the following is greater than 10?

(1) 2 fours (2) 3 twos
(3) 2 x 5 (4) 4 x 5 ( )

Multiplication and Division /6

4. 10 + 10 + 10 + 10 + 10 + 10 + 10 = _____ x 10

Working

(1) 7 (2) 8

(3) 10 (4) 70 ( )

5.

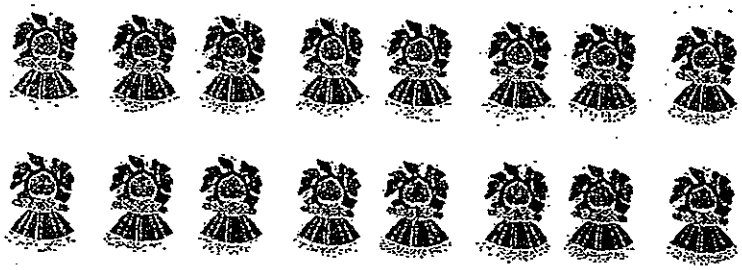

Mrs Chua bought 16 dolls formher 4 daughters each daughtr got the same number of dolls how many dolls did each daughter get?

(1) 16 (2) 8

(3) 4 (4) 2 ( )

6. 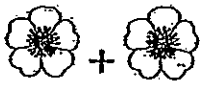 stand for 4 flowers.

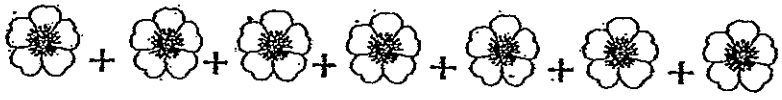

stand for _____ flowers.

(1) 2 (2) 7

(3) 12 (4) 14 ( )

Working

7. What is the missing sign in the box?

$$18 \div 2 = 3 \boxed{} 3$$

(1) + (2) -

(3) x (4) ÷ ( )

8. Miss Goh bought 30 limes
She put themequally into 10 baskets.
How many limes were there in 1 basket?

(1) 3 (2) 20

(3) 30 (4) 40 ( )

9. Which of the following statements is true?

(1) 3 groups of 5 = 5 ÷ 3

(2) 8 groups of 4 = 8 + 8 + 8

(3) 9 x 2 = 6 x 3

(4) 10 x 2 = 12 ( )

Working

10. 100 ÷ _____ = 10

(1) 1 (2) 9

(3) 10 (4) 100 ( )

11. 2 x ☐ = 1 ten 6 ones

The missing number in the box is _____.

(1) 9 (2) 8

(3) 7 (4) 6 ( )

12. How many tens are there altogether in 90?

(1) 7 (2) 8

(3) 9 (4) 10 ( )

Section B (7 X 2 marks = 14 marks)
Write your answers in the blanks provided. Show all mathematical working clearly in the space provided.

Working

13. Fill in the missing number in each number pattern below.

(a) 8 , ☐ ,16, 20 , 24 , 28

(b) 15 , 20 , 25, ☐ , 35 , 40 , 45

14.

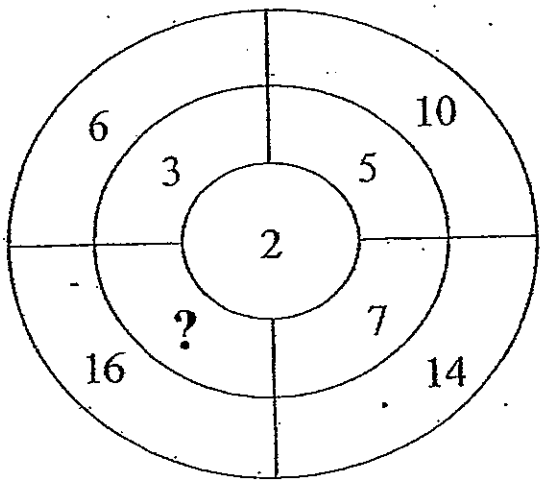

Study the number pattern below.
What is the missing number?

Ans: _____

127

15.

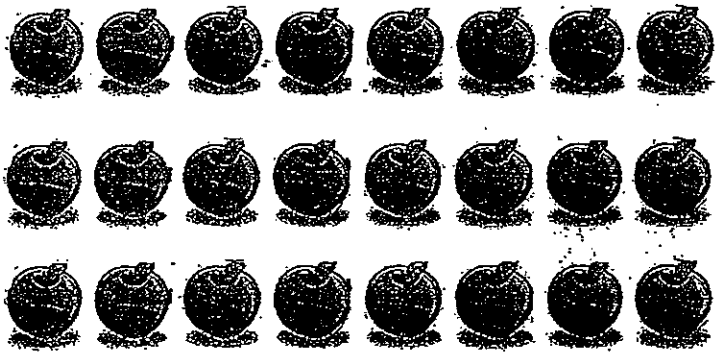

Look at the picture below.
Divide the apples equally into 4 groups.

There will be _____ apples in each group.

16.

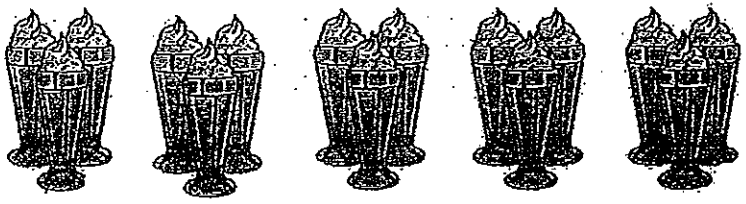

Write one division sentence based on this picture.

☐ ÷ ☐ = ☐

17.

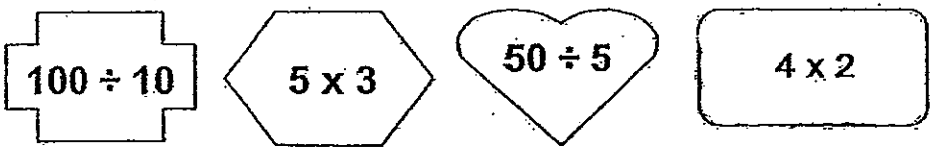

Colour the shape that has the smallest value.

Working

Multiplication and Division /6

Working

18. $6 \times 4 =$ ☆

☆ $\div 3 =$ $\boxed{?}$

The number in the box is _____.

19.

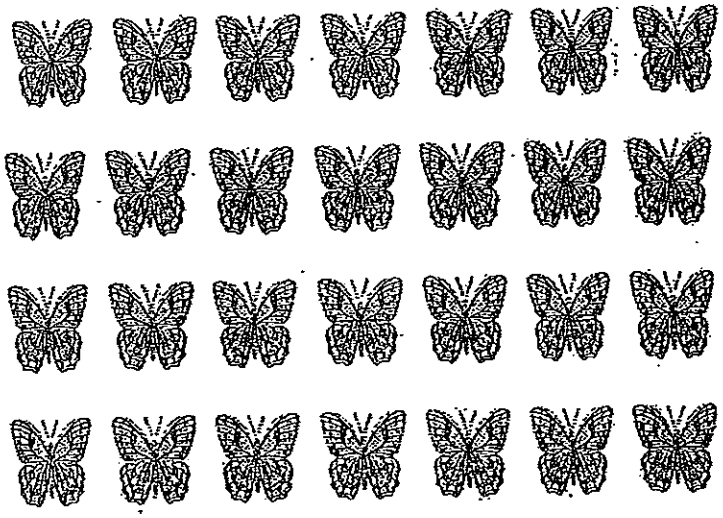

Circle the 28 butterflies to show groups of 4.
How many groups are there?

Ans: _____

Section C (3 x 4 marks = 12 marks)
Write your answers in the blanks provided. Show all mathematical statements and working clearly in the space provided.

20.

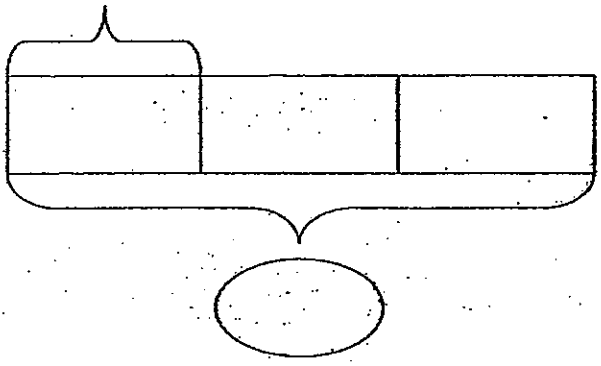

Julie bought 3 trays of cupcakes from a bakery.

There were 8 cupcakes on each tray.

How many cupcakes did Julie buy altogether?

(Complete the model below.)

Julie bought _____ cupcakes altogether.

Working

Multiplication and Division /4

21.

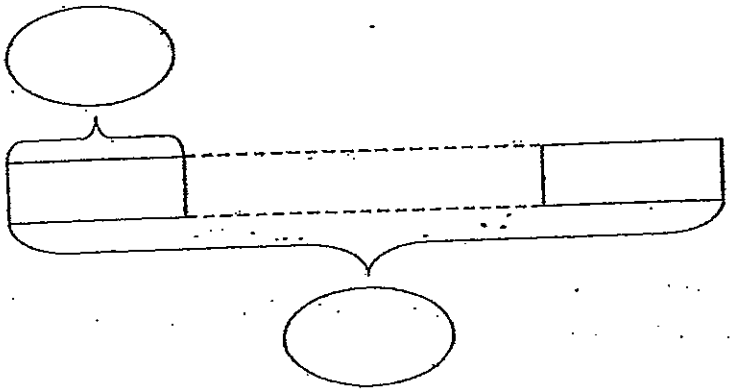

Miss Tan bought 20 almond nuts. Miss Tan put these almond nuts into equal groups of 5. How many groups were there?

(Complete the model below.)

Working

There were _____ groups.

22. David had some marbles. He gave 9 marbles to each of his 4 friends and kept the remaining 10 marbles for himself. How many marbles did David have at first?

Working

David had _____ marbles at first.

END OF PAPER

Multiplication and Division /4

ANSWER SHEET

EXAM PAPER 2012
SCHOOL : CHIJ ST NICHOLAS GIRLS' SCHOOL (PRIMARY)
SUBJECT : PRIMARY 2 - MATHEMATICS
TERM : TOPICAL 2

Section A

Q1.	Q2.	Q3.	Q4.	Q5.	Q6.	Q7.	Q8.	Q9.	Q10.	Q11.	Q12.
4	2	4	1	3	4	3	1	3	3	2	3

Section B

13a. 12
13b. 30
14. 8
15. 6
16. 15÷5=3
17.

18. 8
19. 7

Section C
20. 8x3=24
Julie bought 24 cupcakes altogether.
21. 20÷5=4
There were 4 groups.
22. 9x4=36
36+10=46
David had 46 marbles at first.